Subtraction

Valentine's Day Worksheet

Count the objects and write the numbers.
Then solve the equations.

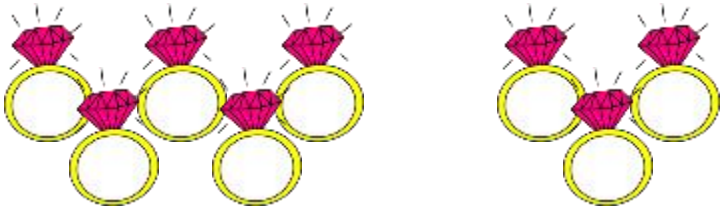

_____ - _____ = ☐

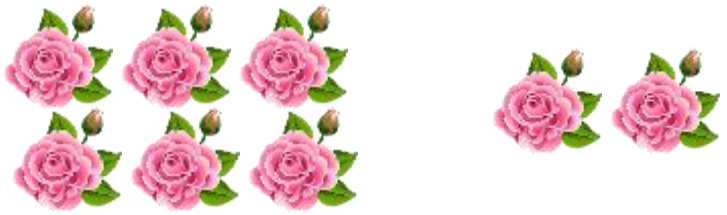

_____ - _____ = ☐

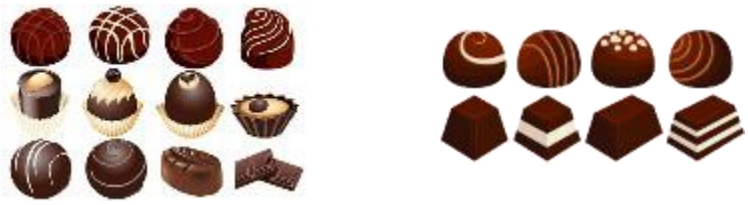

_____ - _____ = ☐

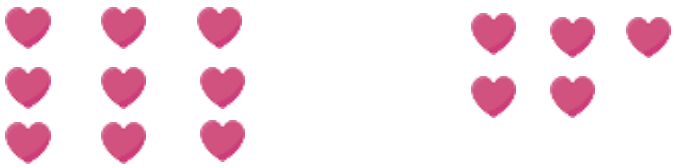

_____ - _____ = ☐

© www.k5learning.com

Subtraction

Valentine's Day Worksheet

Count the objects and write the numbers.
Then solve the equations.

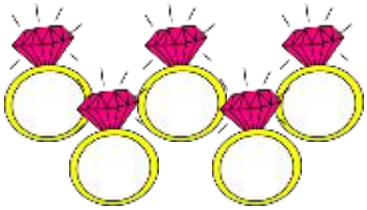
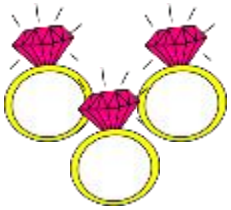

5 - 3 = 2

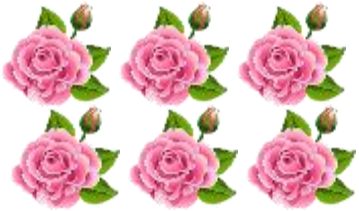
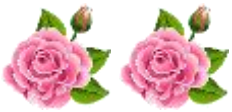

6 - 2 = 4

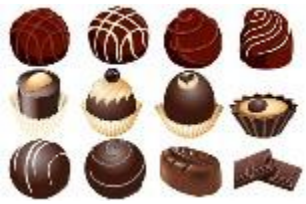
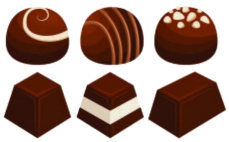

12 - 6 = 6

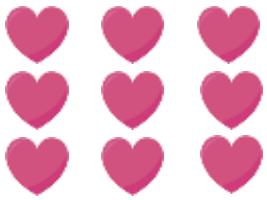
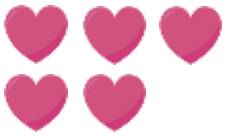

9 - 5 = 4

© www.k5learning.com