Thanksgiving subtraction

Thanksgiving Worksheet

Count the objects and write the numbers.
Then solve the equations.

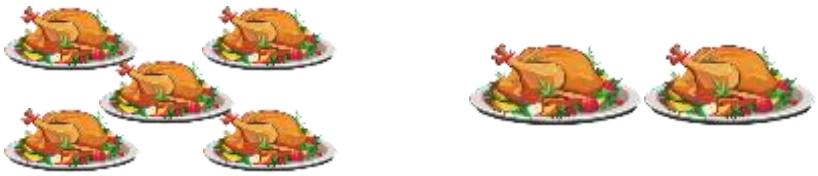

_____ - _____ = ☐

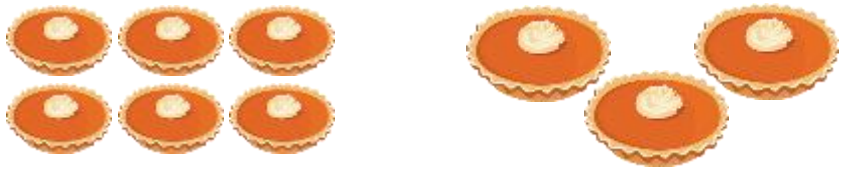

_____ - _____ = ☐

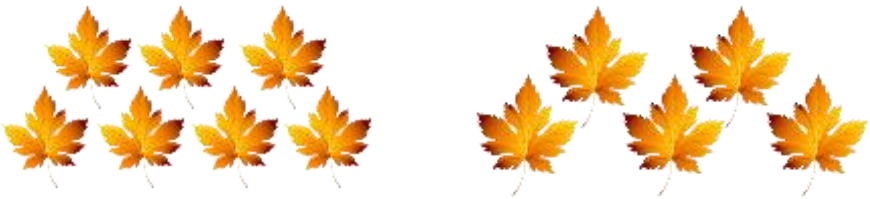

_____ - _____ = ☐

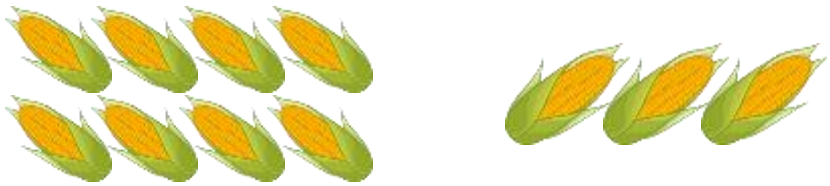

_____ - _____ = ☐

© www.k5learning.com

Thanksgiving subtraction (Answers)

Thanksgiving Worksheet

Count the objects and write the numbers.
Then solve the equations.

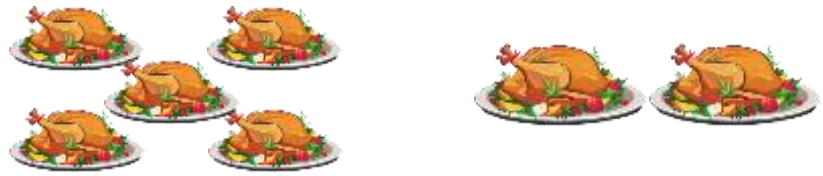

5 - 2 = 3

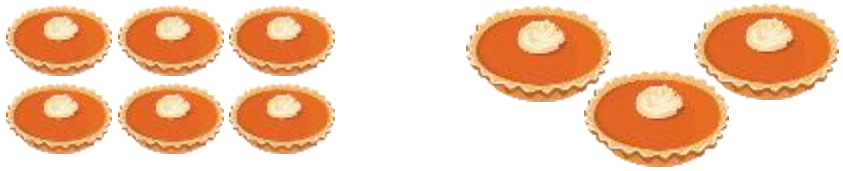

6 - 3 = 3

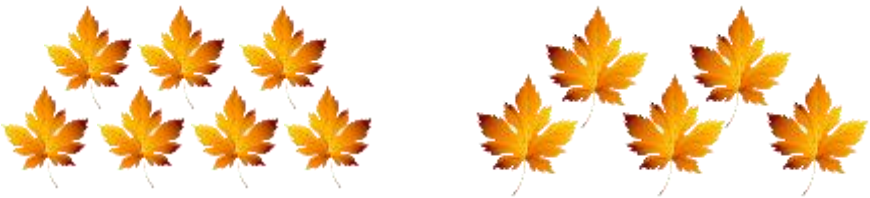

7 - 5 = 2

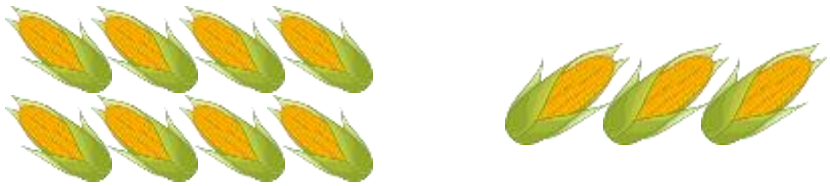

8 - 3 = 5

© www.k5learning.com