Gravity and friction

Grade 3 Science Worksheet

For each situation, draw and label one arrow to show the pull of gravity and one to show the force of friction.

Putting on the brakes to stop a bicycle 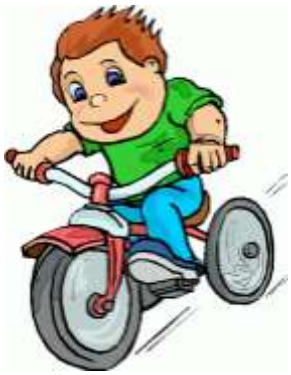	Kid sliding down a slide 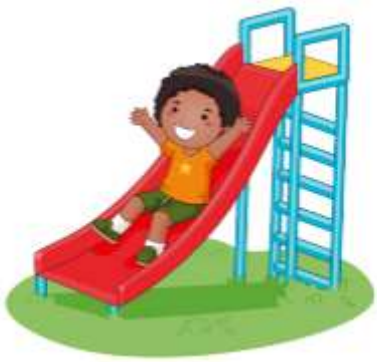
Roller skating 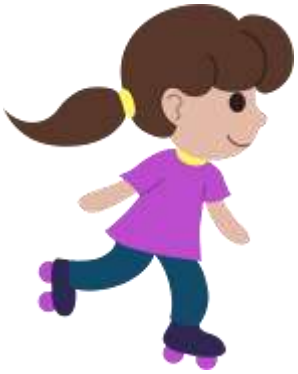	Sledding down a hill 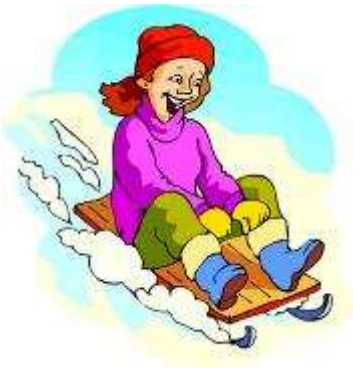
A ball rolling across the ground 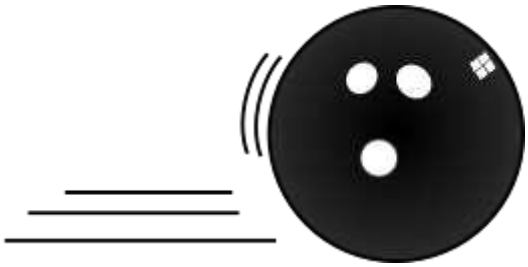	Pushing a box across the floor 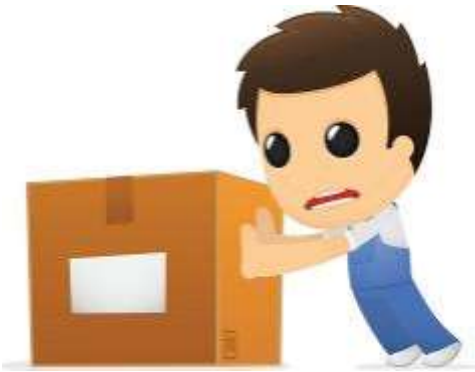

© www.k5learning.com

Answers

Putting on the brakes to stop a bicycle

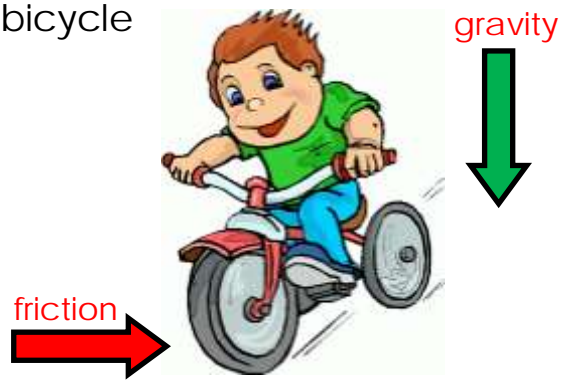

Kid sliding down a slide

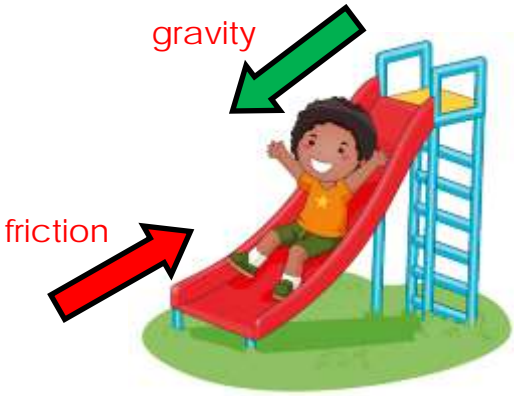

Roller skating

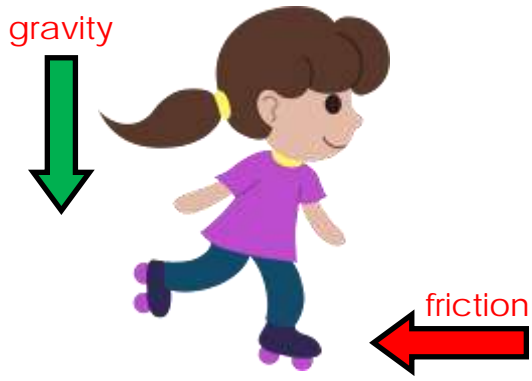

Sledding down a hill

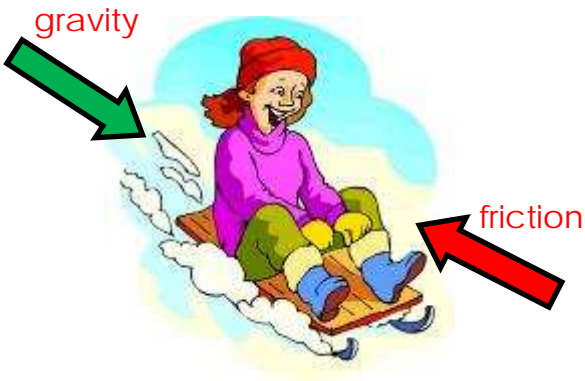

A ball rolling across the ground

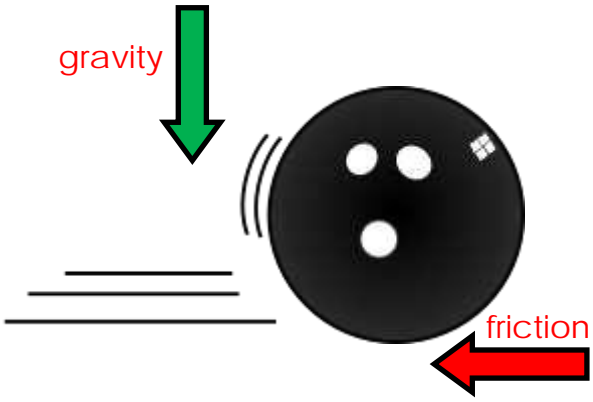

Pushing a box across the floor

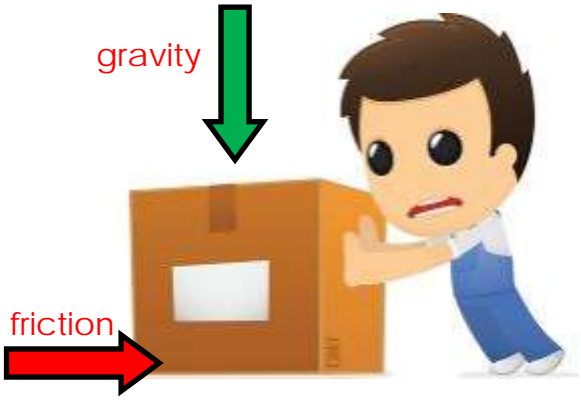

© www.k5learning.com