Balanced or unbalanced forces?

Grade 3 Science Worksheet

Example	Balanced or Unbalanced?	Does it move?	Which direction does it move?
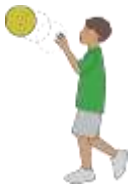			
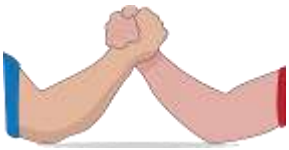			
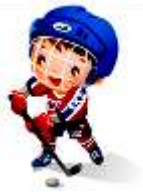			
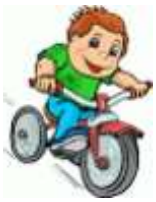			
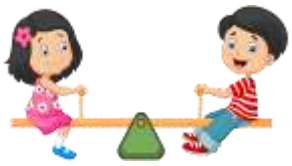			
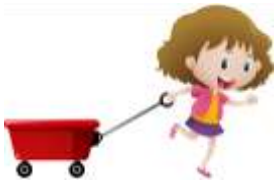			
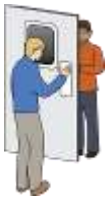			

© www.k5learning.com

Answers

Example	Balanced or Unbalanced?	Does it move?	Which direction does it move? Draw an arrow.
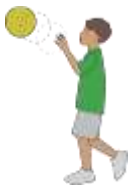	Unbalanced	Yes	←
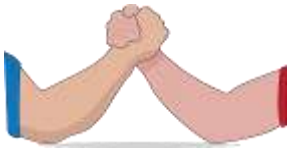	Balanced	No	
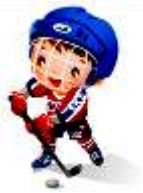	Unbalanced	Yes	←
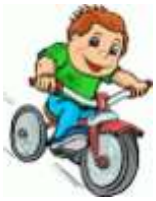	Unbalanced	Yes	→
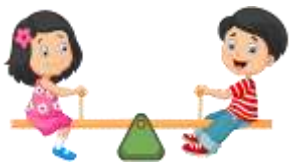	Balanced	No	
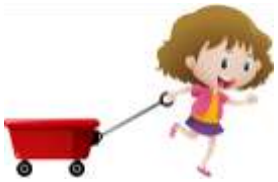	Unbalanced	Yes	→
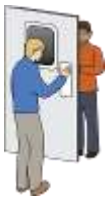	Unbalanced	Yes	→ OR ←

© www.k5learning.com