Human life cycle

Grade 2 Science Worksheet

Number the stages from 1-6 and write the label for each stage.

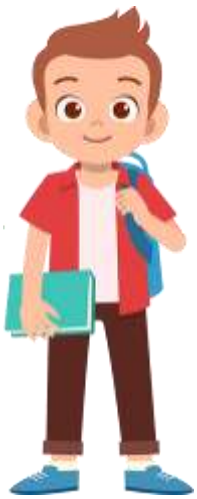	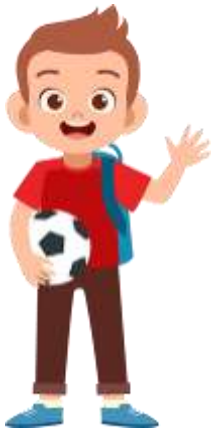	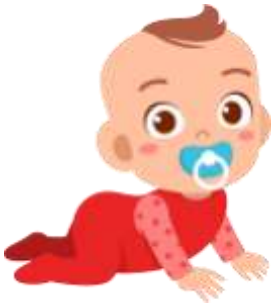
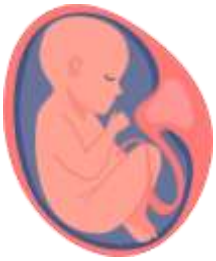	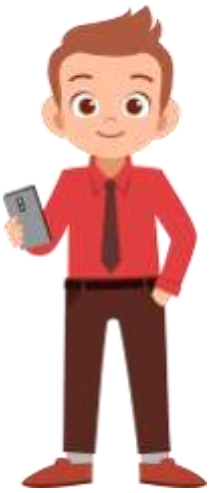	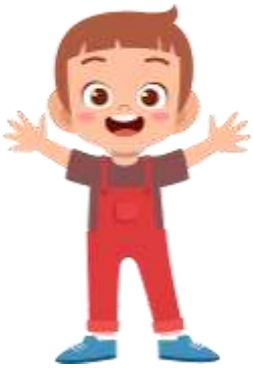

© www.k5learning.com

Answers

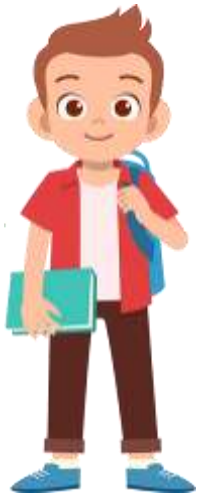	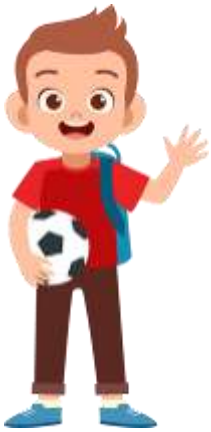	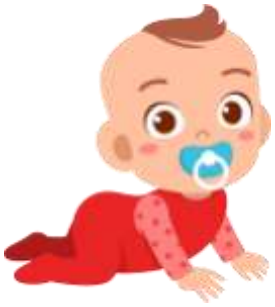
5 - teenager	**4** - child	**2** - infant
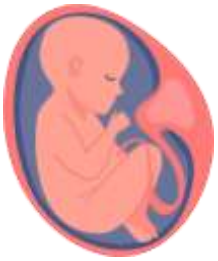	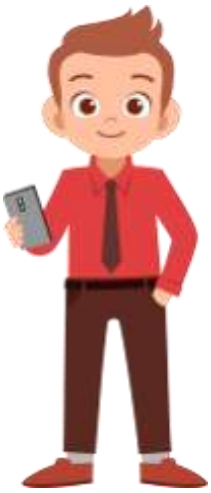	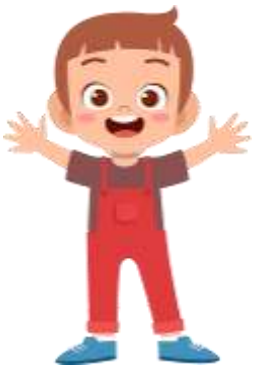
1 - pre-natal	**6** - adult	**3** - toddler

© www.k5learning.com