Types of Quadrilaterals

Grade 6 Geometry Worksheet

Identify the type of quadrilateral.

1.

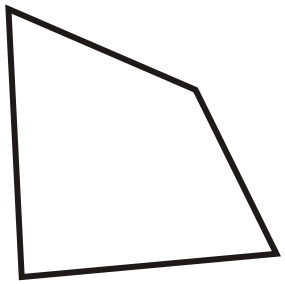

_____

2.

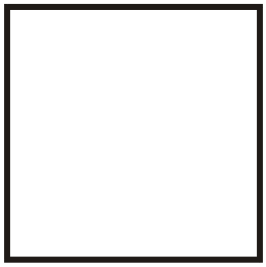

_____

3.

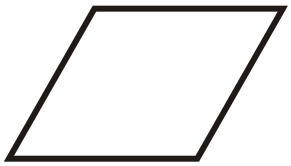

_____

4.

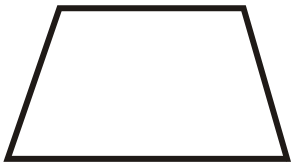

_____

5.

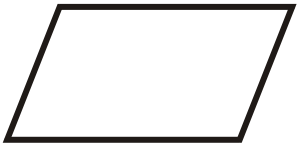

_____

6.

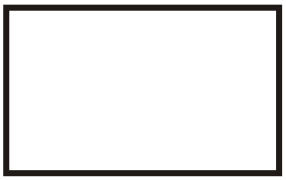

_____

7.

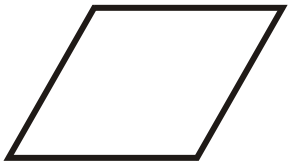

_____

8.

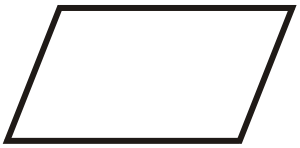

_____

9.

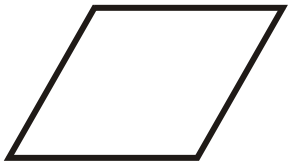

_____

© www.k5learning.com

Types of Quadrilaterals

Grade 6 Geometry Worksheet

Identify the type of quadrilateral.

1.

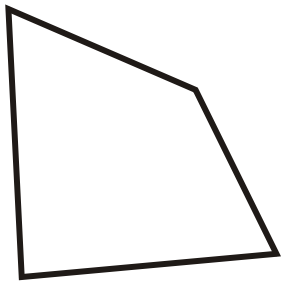

Irregular Quadrilateral

2.

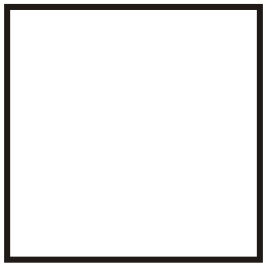

Square

3.

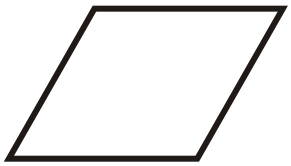

Rhombus

4.

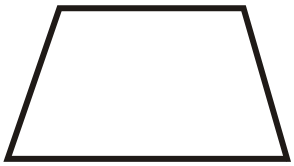

Trapezoid

5.

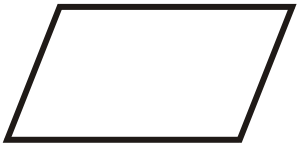

Parallelogram

6.

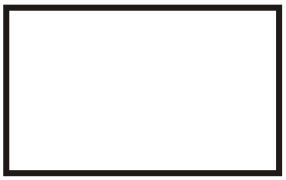

Rectangle

7.

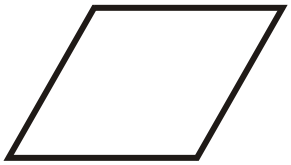

Rhombus

8.

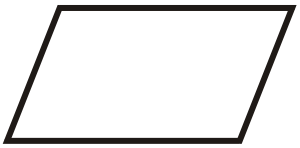

Parallelogram

9.

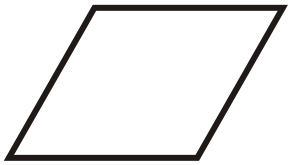

Rhombus

© www.k5learning.com