Drawing views of 3-D models

Grade 5 Geometry Worksheet

Draw the appropriate view for each of the models.

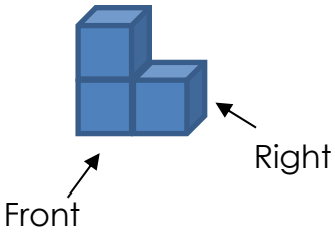	Front view 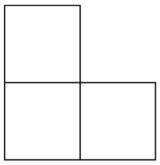	Right view 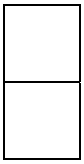
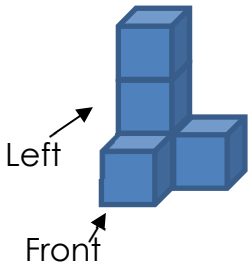	Front view	Left view
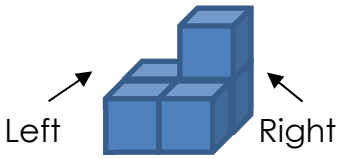	Left view	Right view
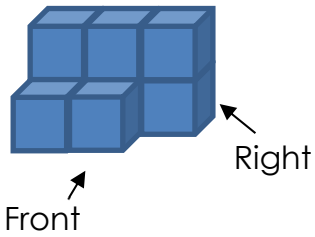	Front view	Right view
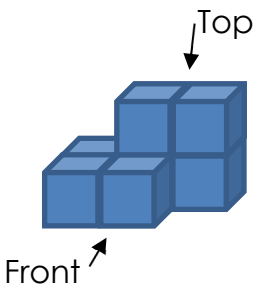	Top view	Front view

© www.k5learning.com

Answers

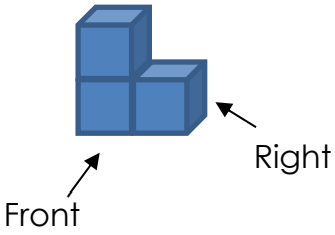	Front view 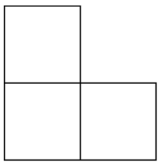	Right view 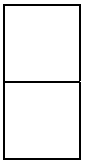
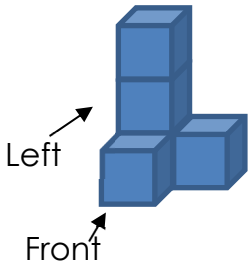	Front view 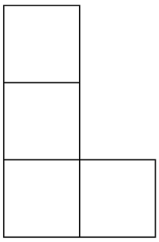	Left view 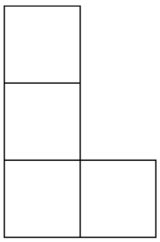
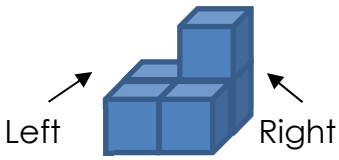	Left view 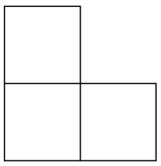	Right view 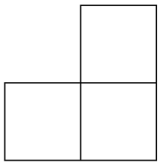
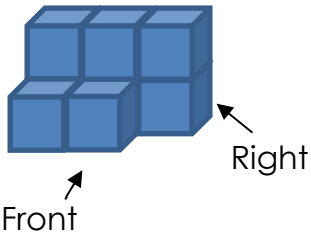	Front view 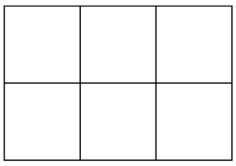	Right view 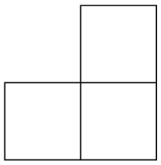
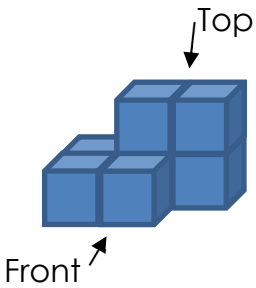	Top view 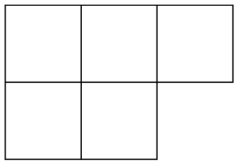	Front view 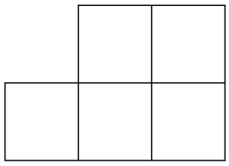

© www.k5learning.com