Tessellations

Grade 4 Geometry Worksheet

Check the boxes for the shapes (or combination of shapes) that can form a tessellation.

Tessellations cover a flat surface with no overlaps or gaps.

☐ 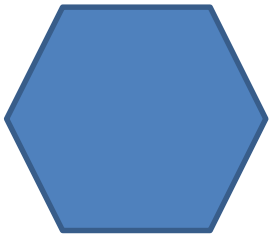	☐ 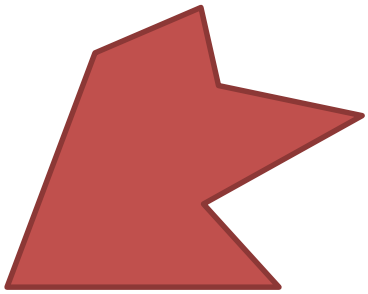
☐ 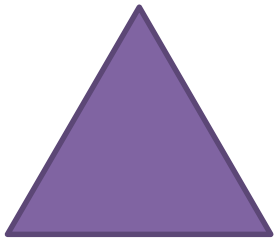	☐ 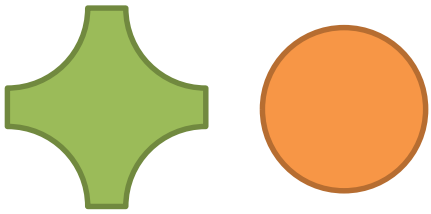
☐ 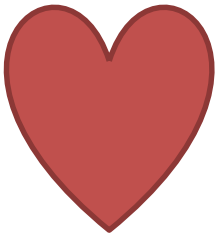	☐ 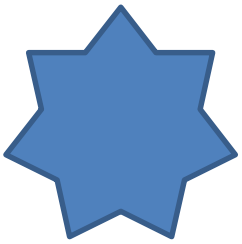
☐ 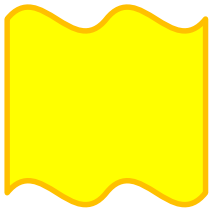	☐ 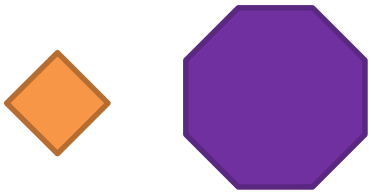

© www.k5learning.com

Answers

☑ 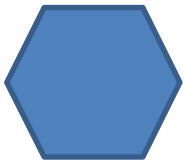	☐ 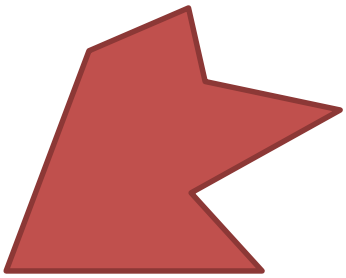
☑ 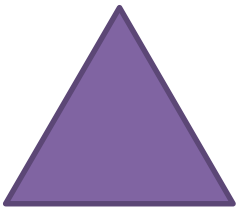	☑ 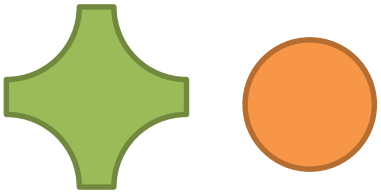
☐ 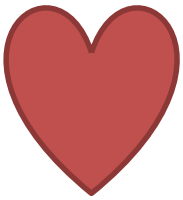	☐ 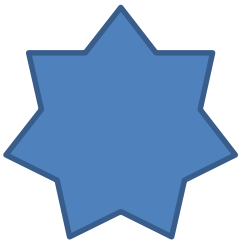
☑ 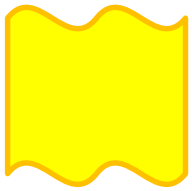	☑ 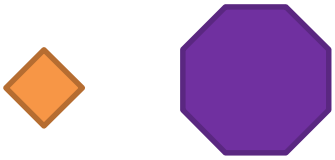

© www.k5learning.com