Lines of symmetry

Grade 4 Geometry Worksheet

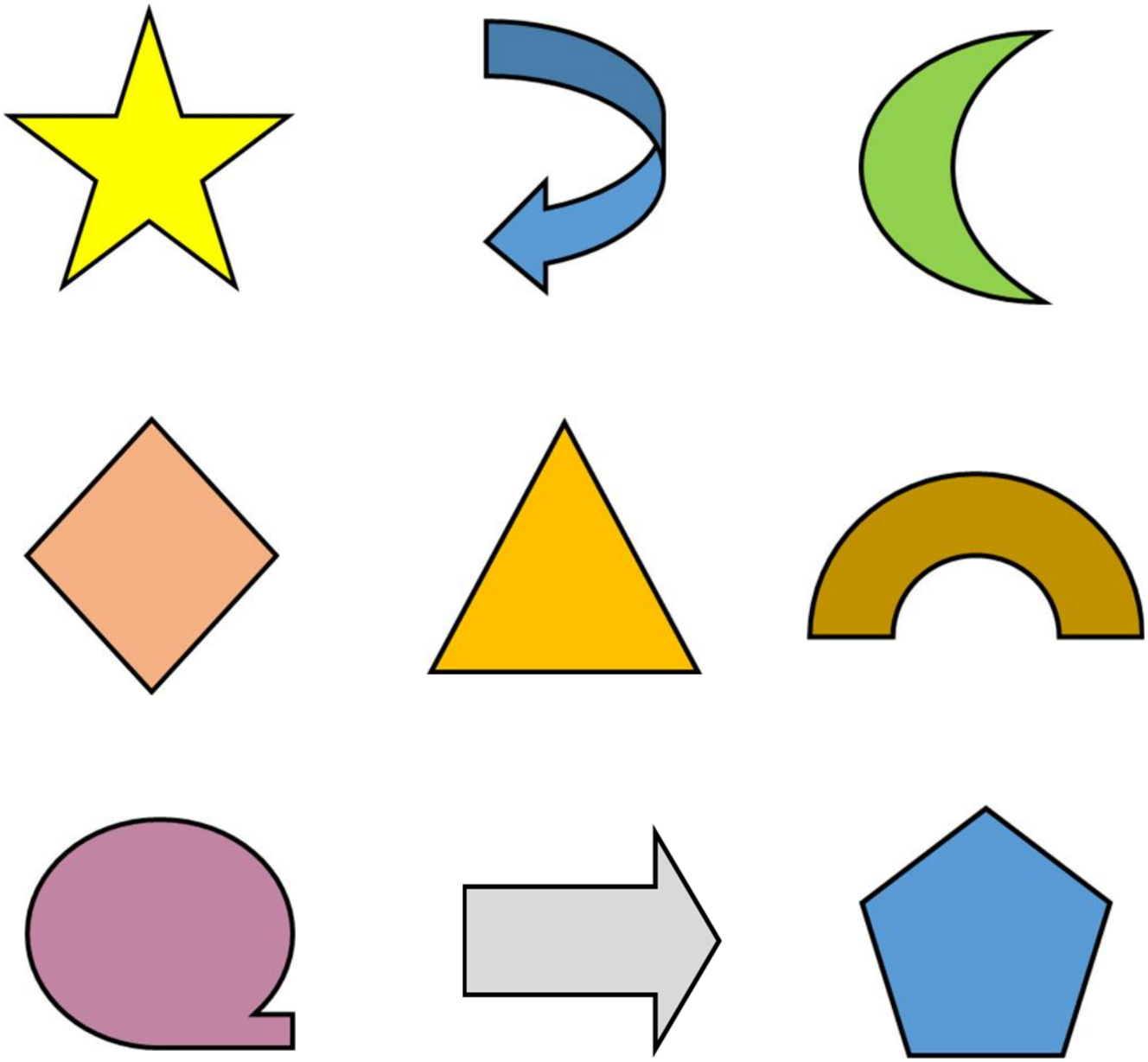

If a shape below has lines of symmetry, draw them. If a shape does not have any lines of symmetry, draw an X through it.

© www.k5learning.com

Answers

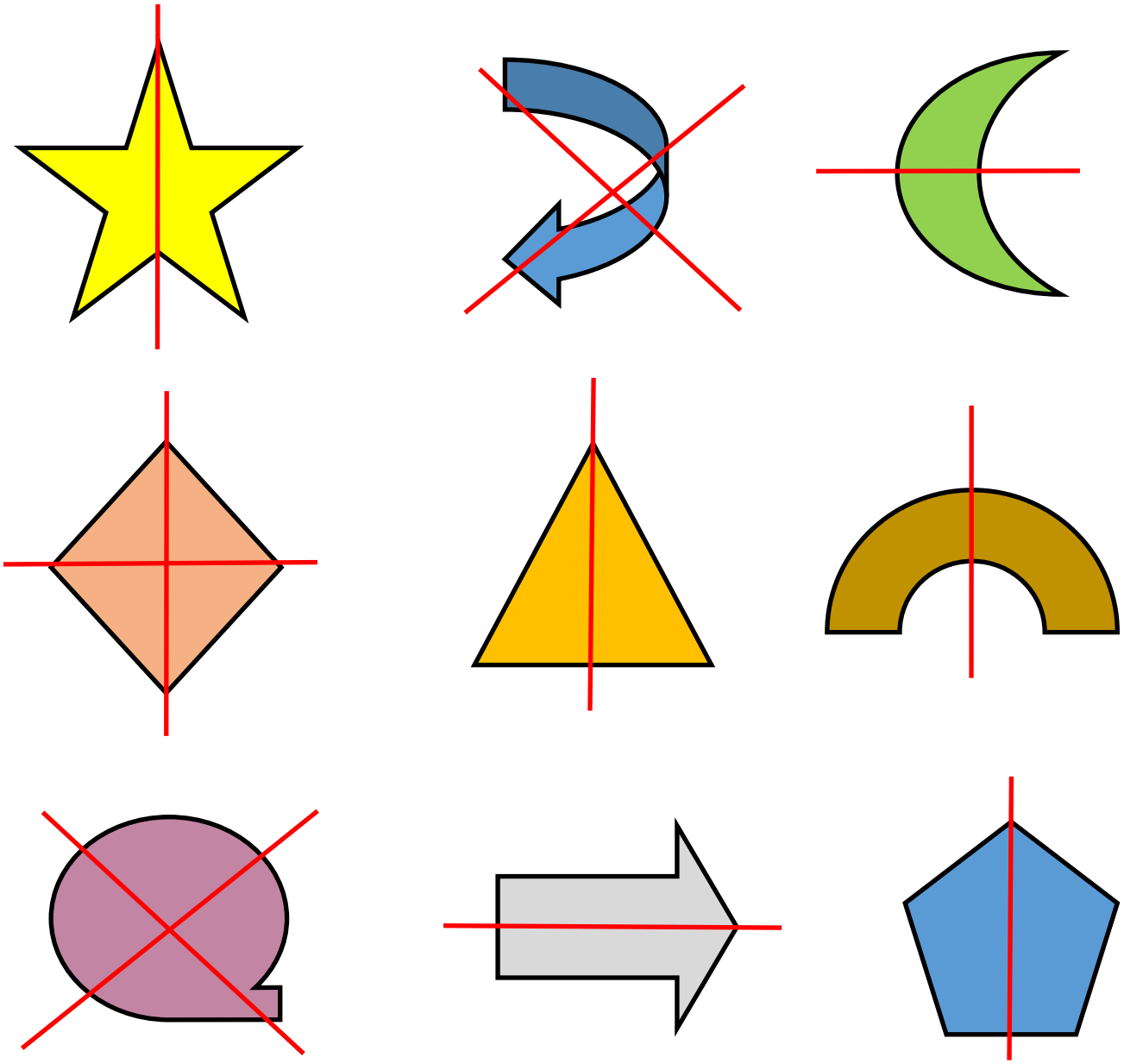

© www.k5learning.com