Telling time - 5 minute intervals (draw the clock)

Grade 3 Time Worksheet

Draw the time shown on each clock.

1. 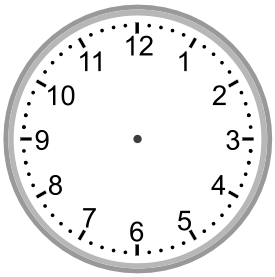

4:45

2. 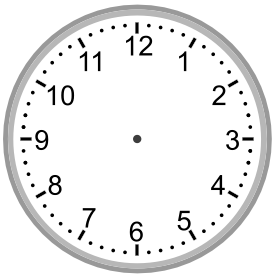

4:05

3. 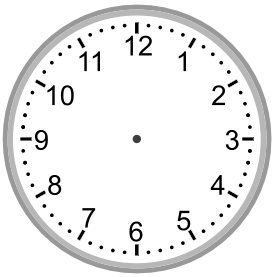

9:40

4. 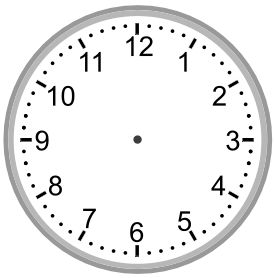

8:00

5. 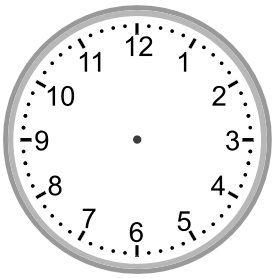

8:20

6. 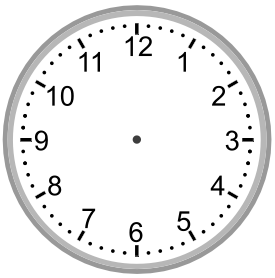

8:10

7. 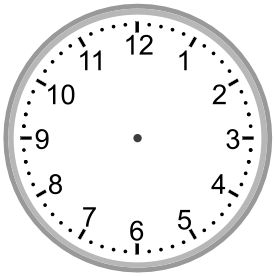

12:35

8. 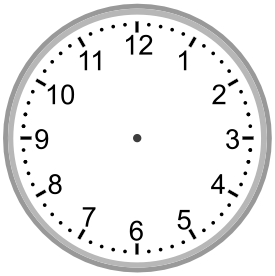

4:25

9. 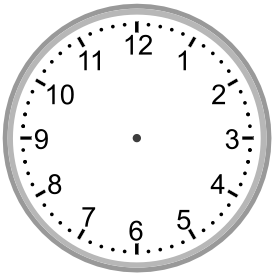

3:05

© www.k5learning.com

Telling time - 5 minute intervals (draw the clock)

Grade 3 Time Worksheet

Draw the time shown on each clock.

1. 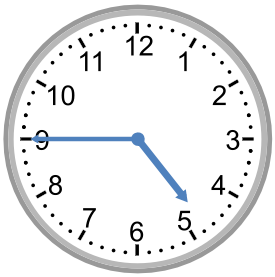

4:45

2. 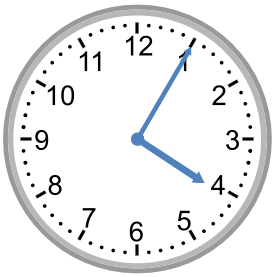

4:05

3. 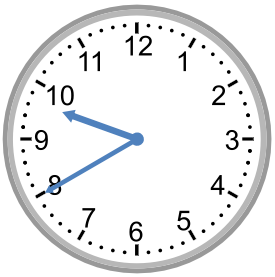

9:40

4. 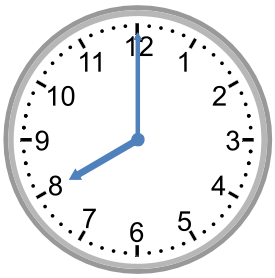

8:00

5. 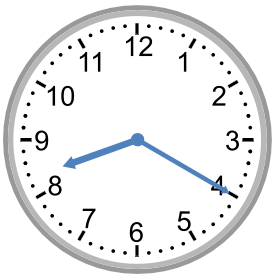

8:20

6. 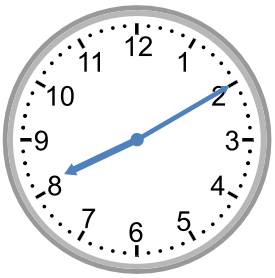

8:10

7. 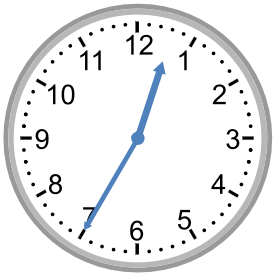

12:35

8. 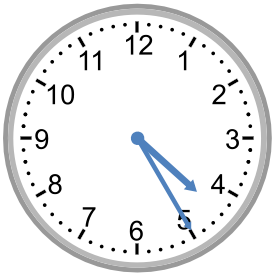

4:25

9. 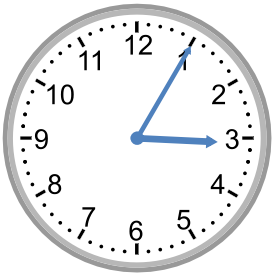

3:05

© www.k5learning.com