Comparing angles with right angles

Grade 3 Geometry Worksheet

Are the following angles are smaller than, larger than or equal to a right angle?

Smaller / Larger / Right	Smaller / Larger / Right	Smaller / Larger / Right	Smaller / Larger / Right
Smaller / Larger / Right	Smaller / Larger / Right	Smaller / Larger / Right	Smaller / Larger / Right
Smaller / Larger / Right	Smaller / Larger / Right	Smaller / Larger / Right	Smaller / Larger / Right
Smaller / Larger / Right	Smaller / Larger / Right	Smaller / Larger / Right	Smaller / Larger / Right

© www.k5learning.com

Answers

Larger than	Right	Larger than	Smaller than
Smaller than	Right	Smaller than	Smaller than
Right	Larger than	Smaller than	Right
Smaller than	Larger than	Right	Larger than