Parallel, perpendicular and intersecting lines

Grade 3 Geometry Worksheet

Fill in the blanks with “parallel”, “perpendicular” or “intersecting”.

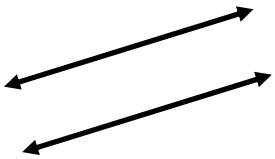 _____	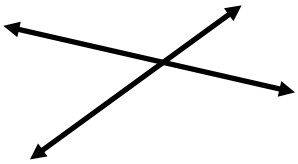 _____	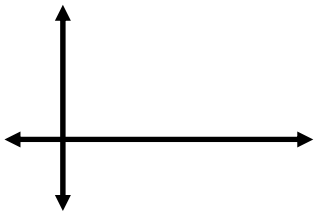 _____
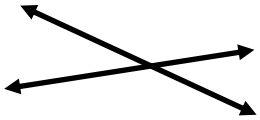 _____	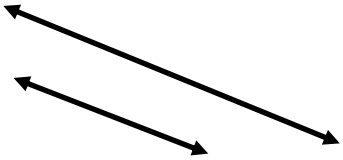 _____	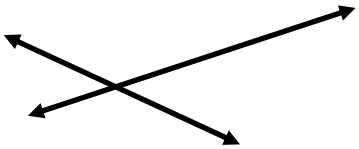 _____
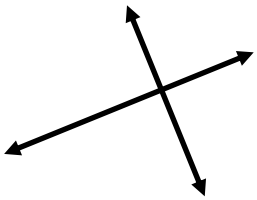 _____	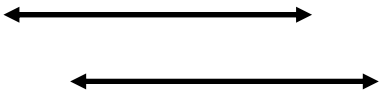 _____	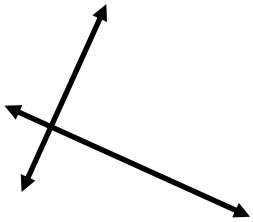 _____
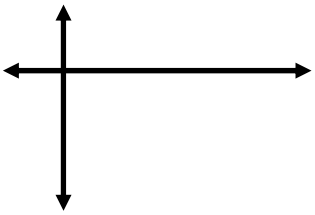 _____	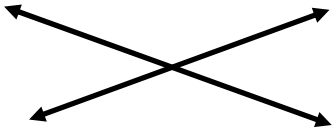 _____	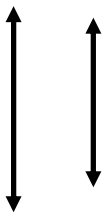 _____

© www.k5learning.com

Answers

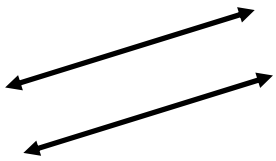 parallel	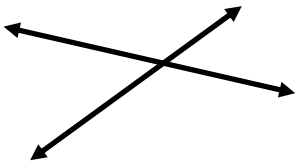 intersecting	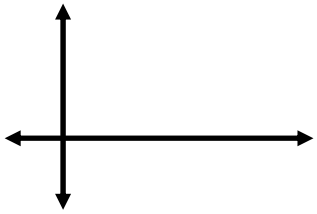 perpendicular
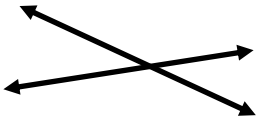 intersecting	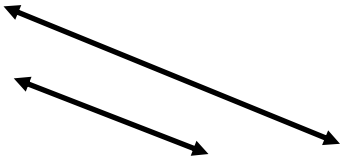 parallel	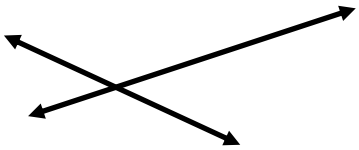 intersecting
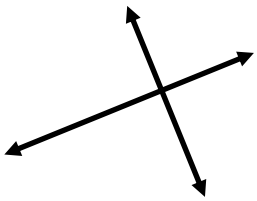 perpendicular	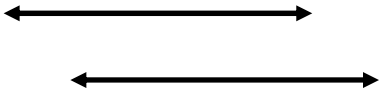 parallel	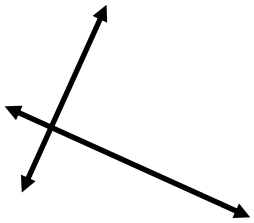 perpendicular
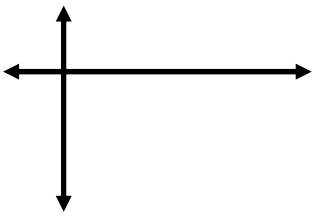 perpendicular	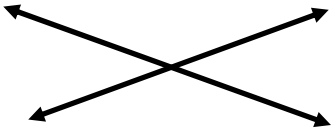 intersecting	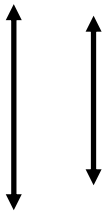 parallel

© www.k5learning.com