Lines, segments, and rays

Grade 3 Geometry Worksheet

Circle the correct description:.

Line / Ray / Line Segment	Line / Ray / Line Segment	Line / Ray / Line Segment	Line / Ray / Line Segment
Line / Ray / Line Segment	Line / Ray / Line Segment	Line / Ray / Line Segment	Line / Ray / Line Segment
Line / Ray / Line Segment	Line / Ray / Line Segment	Line / Ray / Line Segment	Line / Ray / Line Segment
Line / Ray / Line Segment	Line / Ray / Line Segment	Line / Ray / Line Segment	Line / Ray / Line Segment

© www.k5learning.com

Answers

Line Segment	Ray	Line Segment	Line
Ray	Line	Line Segment	Ray
Ray	Line Segment	Line	Ray
Line	Ray	Line	Line Segment