Lines of symmetry

Grade 3 Geometry Worksheet

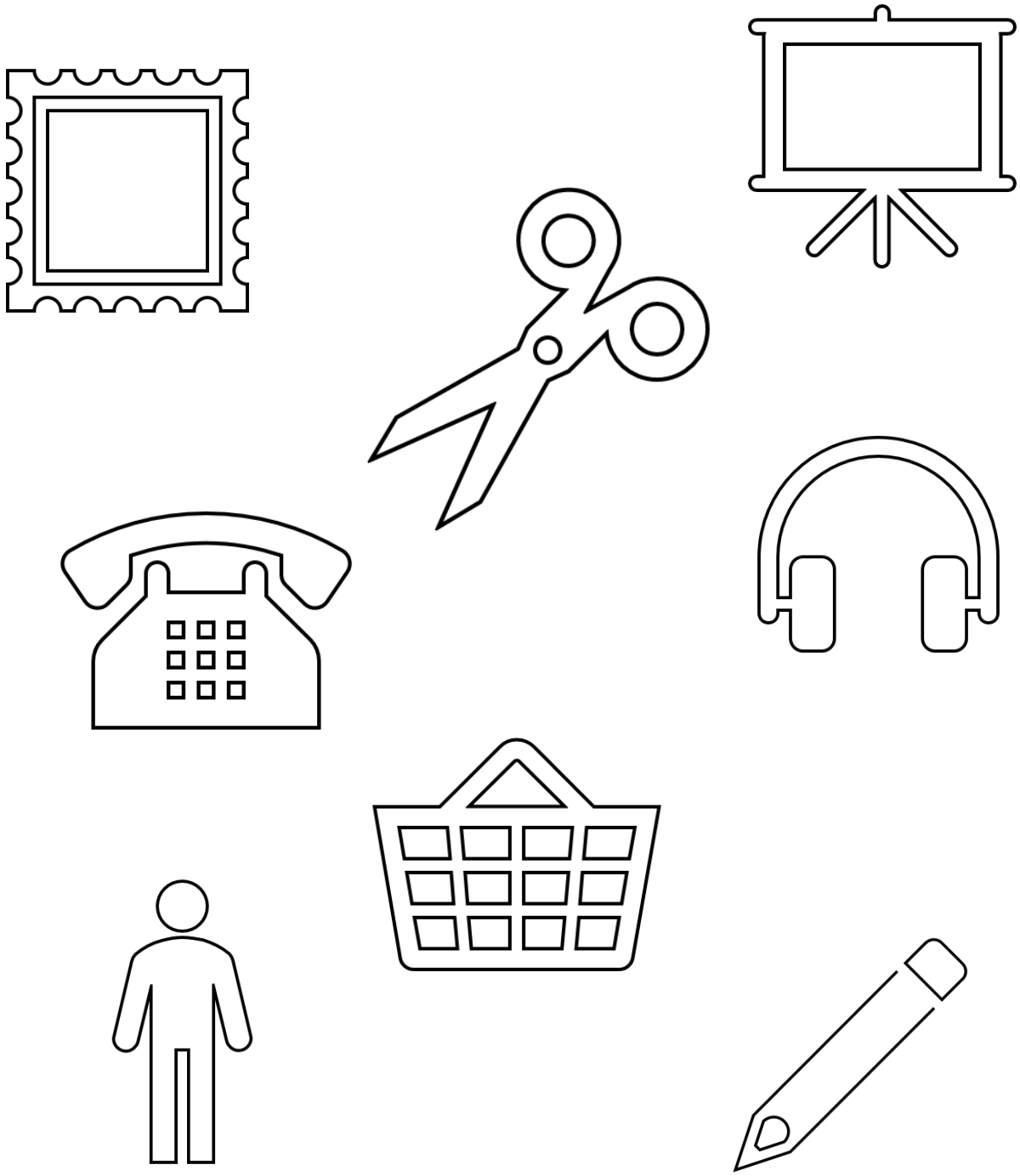

Draw the line of symmetry which cuts the following shapes in half evenly.
Hint: Some shapes can be cut in more than one way.

Answers

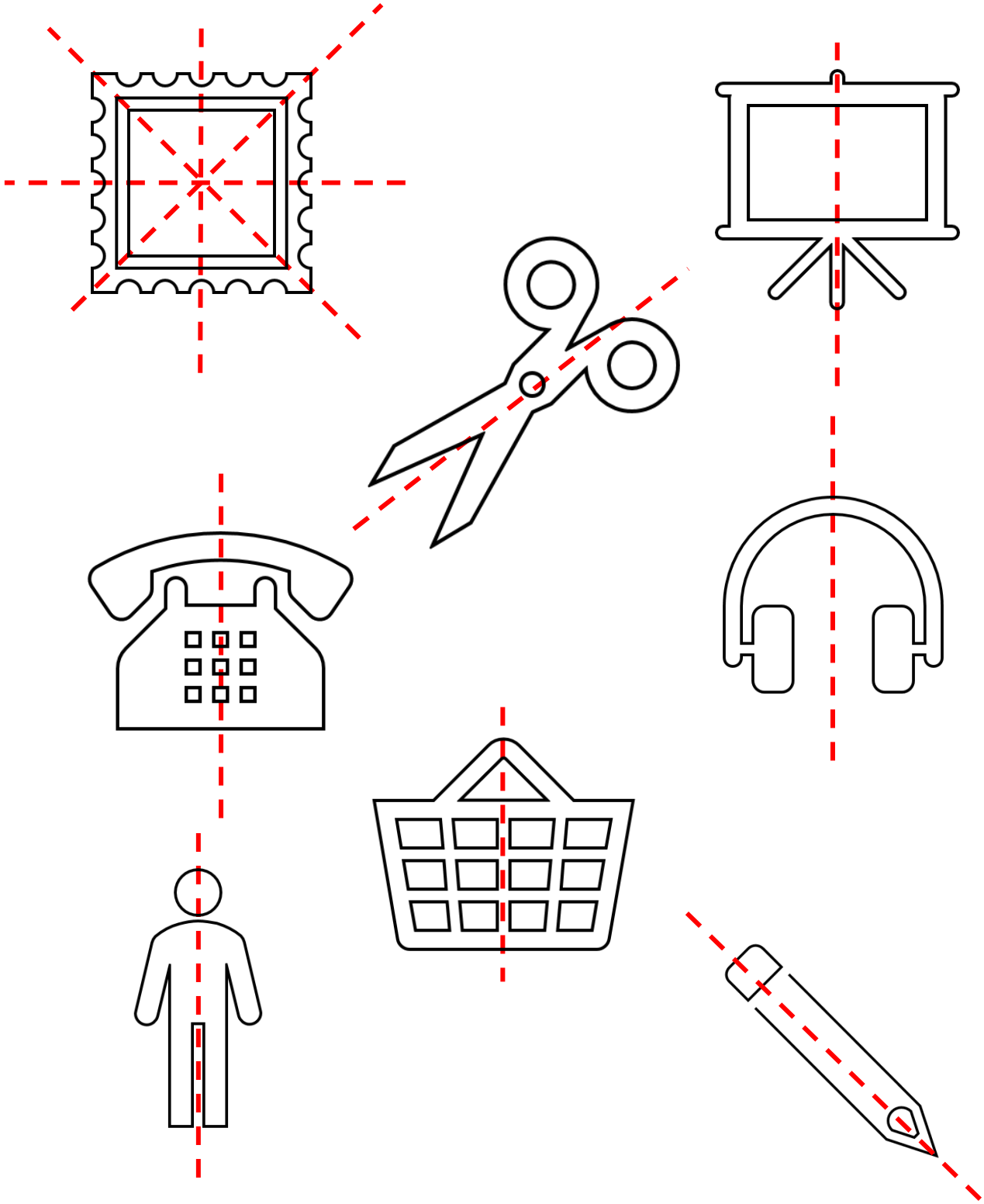