Lines of symmetry

Grade 3 Geometry Worksheet

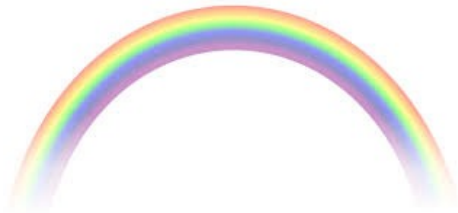

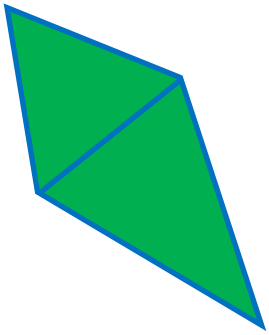

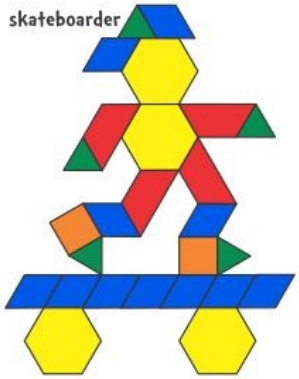

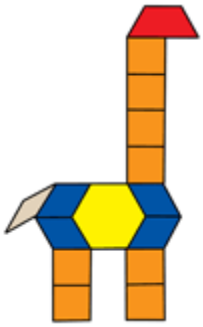

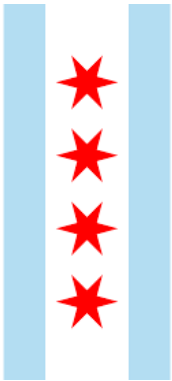

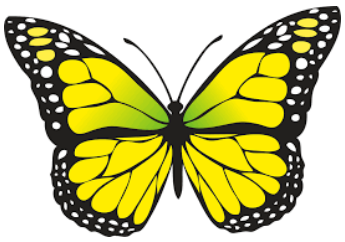

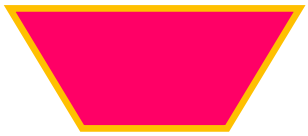

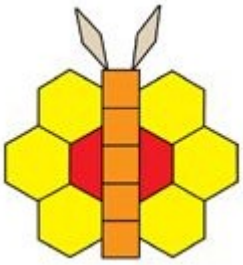

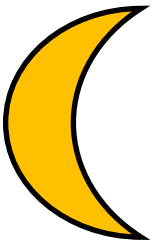

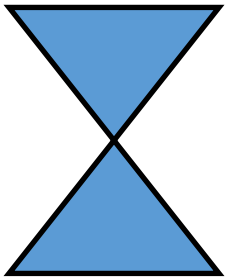

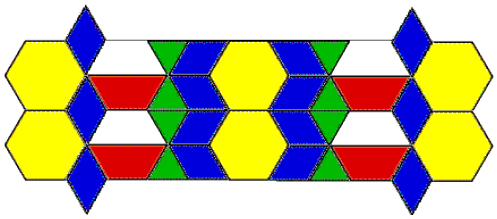

Draw the line(s) of symmetry on each shape. If a shape has no lines of symmetry, draw an X through it.

Lines of symmetry

Geometry Worksheet

Answers:

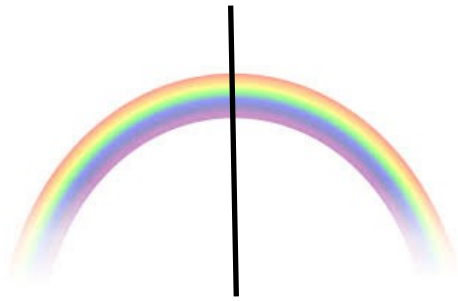

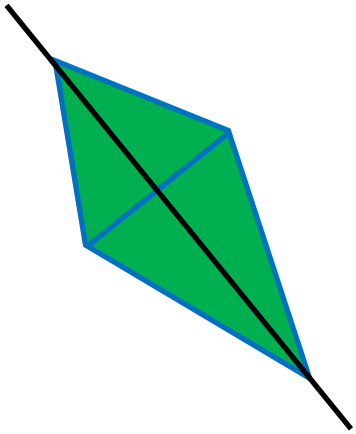

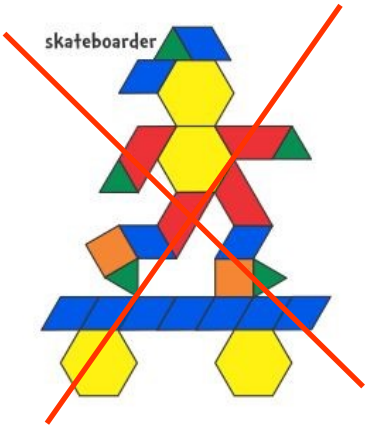

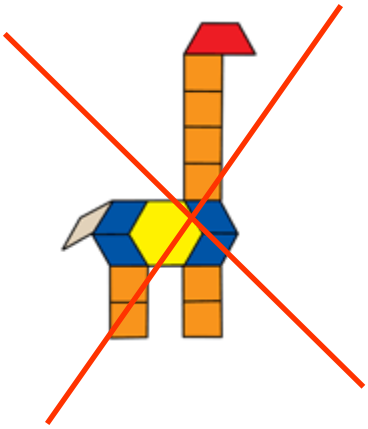

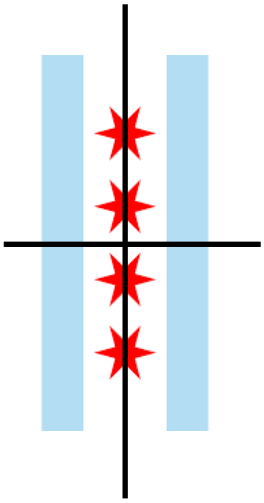

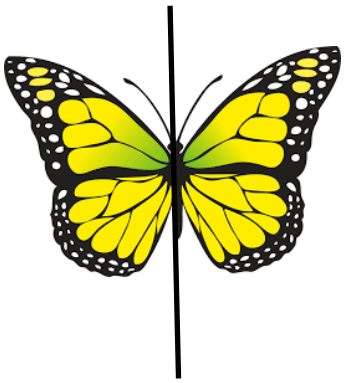

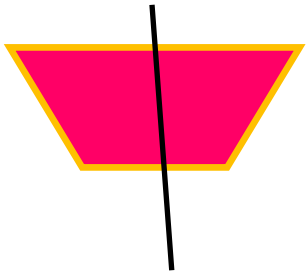

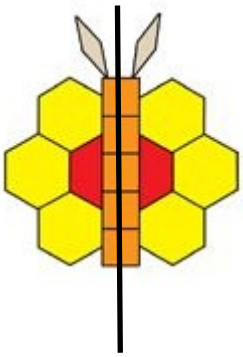

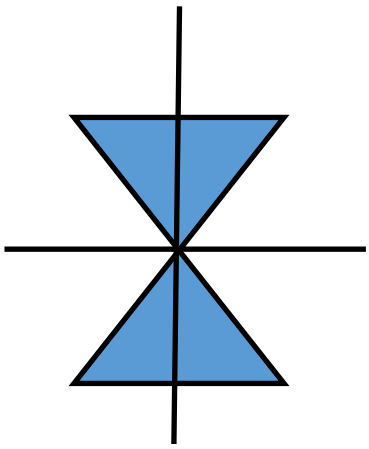

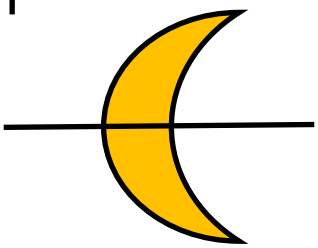

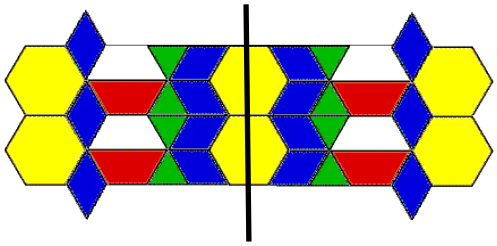