Completing a Polygon

Grade 3 Geometry Worksheet

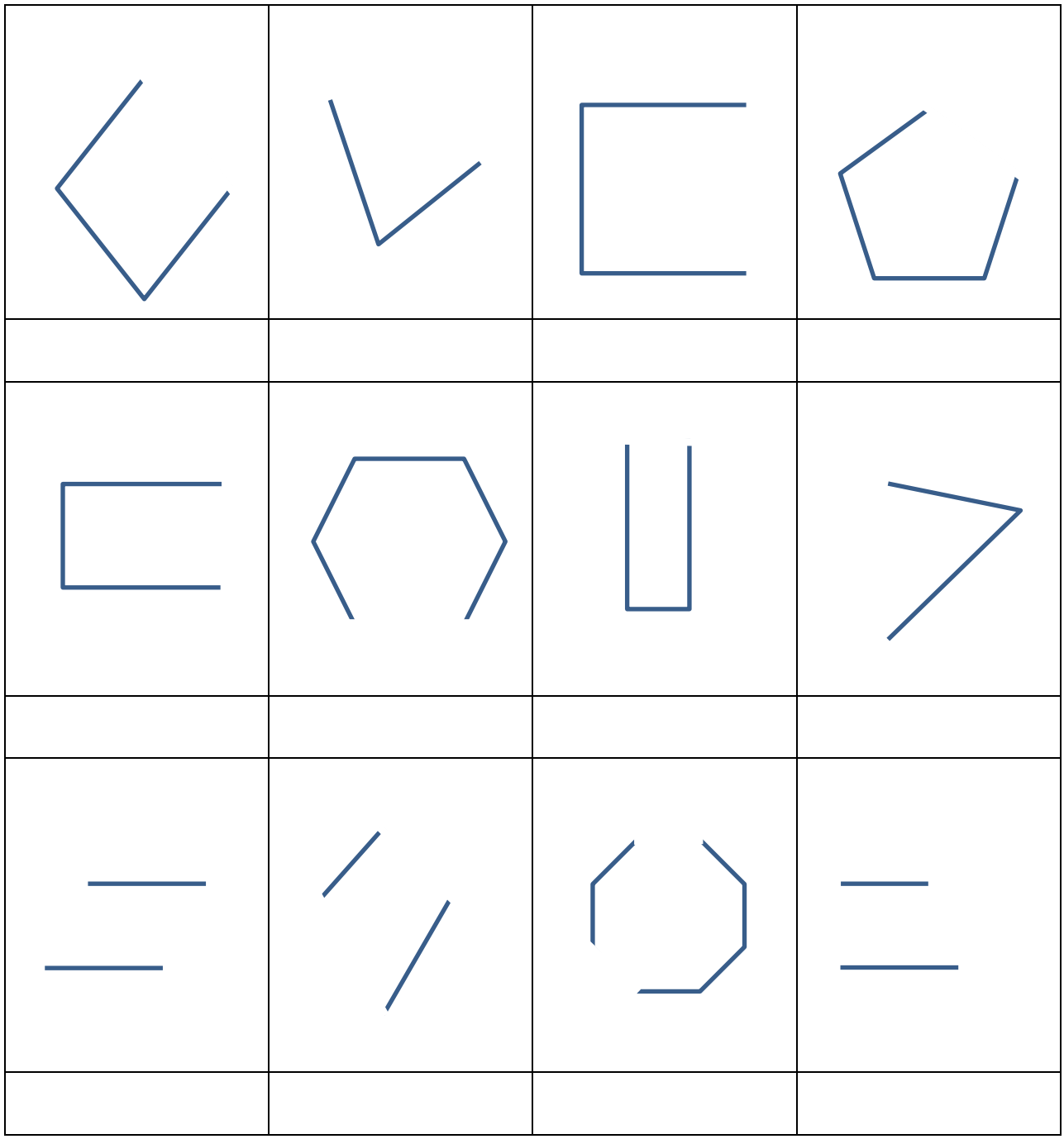

Complete the following polygons by drawing the missing lines. Name the polygon in the space below the shape.

Answers

Rhombus	Triangle	Square	Pentagon
Rectangle	Hexagon	Rectangle	Triangle
Parallelogram	Kite	Octagon	Trapezoid