Classifying angles

Grade 3 Geometry Worksheet

Circle the correct names for the following angles.

Right / Obtuse / Acute	Right / Obtuse / Acute	Right / Obtuse / Acute	Right / Obtuse / Acute
Right / Obtuse / Acute	Right / Obtuse / Acute	Right / Obtuse / Acute	Right / Obtuse / Acute
Right / Obtuse / Acute	Right / Obtuse / Acute	Right / Obtuse / Acute	Right / Obtuse / Acute
Right / Obtuse / Acute	Right / Obtuse / Acute	Right / Obtuse / Acute	Right / Obtuse / Acute

© www.k5learning.com

Answers

Obtuse	Acute	Right	Acute
Right	Obtuse	Acute	Acute
Obtuse	Obtuse	Acute	Right
Acute	Right	Right	Obtuse