Areas of rectangles using a grid

Grade 3 Geometry Worksheet

If each of the square is 1 square unit (shown below), find the area for the rectangles shown below.

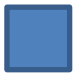 = 1 square unit

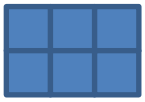	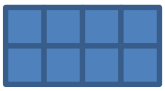
_____	_____
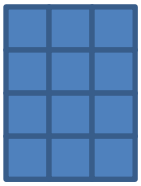	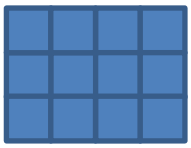
_____	_____
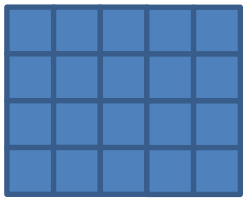	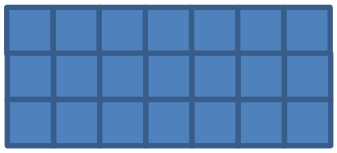
_____	_____
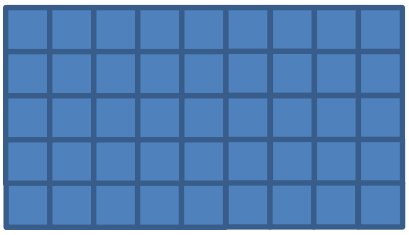	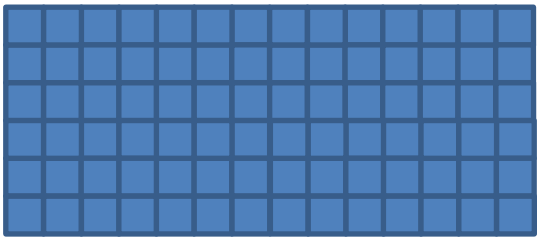
_____	_____

Answers

6 square units	8 square units
12 square units	12 square units
20 square units	21 square units
45 square units	84 square units