Draw rectangles of a given area

Grade 3 Geometry Worksheet

Draw rectangles of the given area that can fit in the grid below.

Area = 16 square units	Area = 30 square units
Area = 27 square units	Area = 48 square units
Area = 60 square units	Area = 121 square units

© www.k5learning.com

Answers

Area = 16 square units 2 columns AND 8 rows 4 columns AND 4 rows 16 columns AND 1 row	Area = 30 square units 2 columns AND 15 rows 3 columns AND 10 rows 5 columns AND 6 rows 6 columns AND 5 rows 10 columns AND 3 rows 15 columns AND 2 rows
Area = 27 square units 3 columns AND 9 rows 9 columns AND 3 rows	Area = 48 square units 4 columns AND 12 rows 6 columns AND 8 rows 8 columns AND 6 rows 12 columns AND 4 rows
Area = 60 square units 4 columns AND 15 rows 5 columns AND 12 rows 6 columns AND 10 rows 10 columns AND 6 rows 12 columns AND 5 rows 15 columns AND 4 rows 20 columns AND 3 rows	Area = 121 square units 11 columns AND 11 rows