Telling time - quarter hours

Grade 2 Time Worksheet

Write the time below each clock.

1. 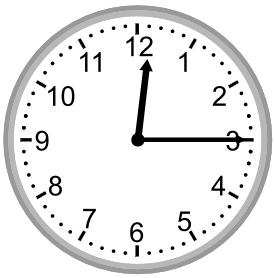

2. 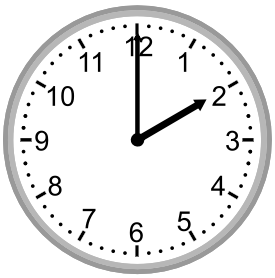

3. 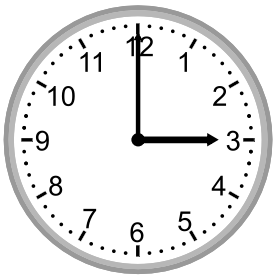

4. 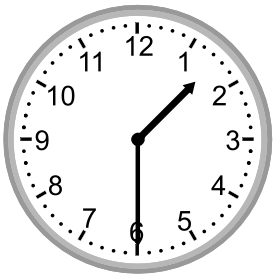

5. 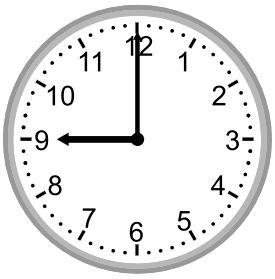

6. 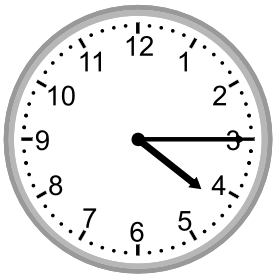

7. 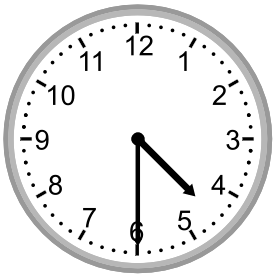

8. 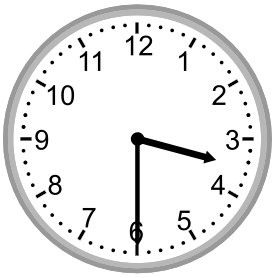

9. 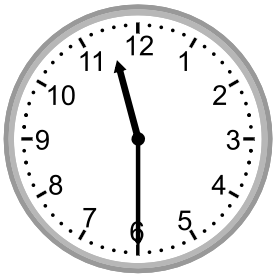

© www.k5learning.com

Telling time - quarter hours

Grade 2 Time Worksheet

Write the time below each clock.

1. 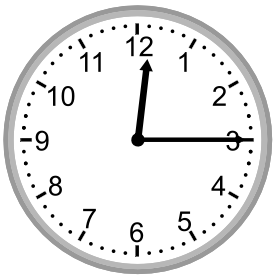

12:15

2. 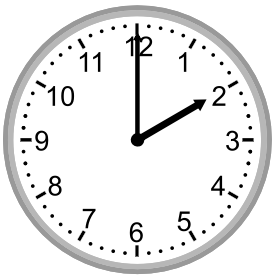

2:00

3. 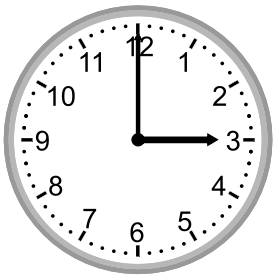

3:00

4. 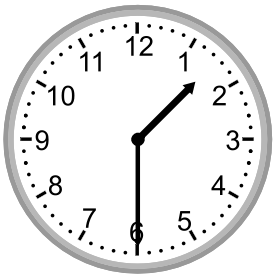

1:30

5. 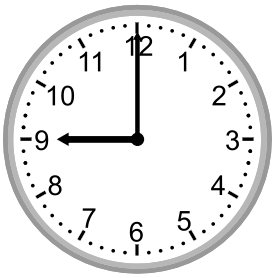

9:00

6. 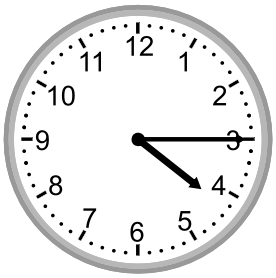

4:15

7. 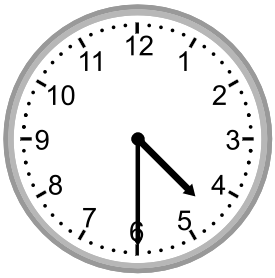

4:30

8. 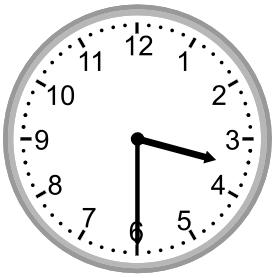

3:30

9. 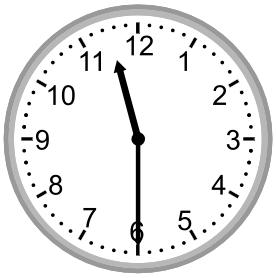

11:30

© www.k5learning.com