Telling time - quarter hours

Grade 2 Time Worksheet

Write the time below each clock.

1.

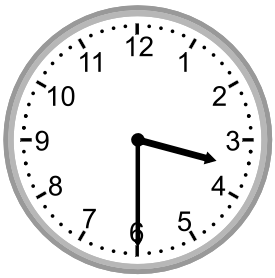

2.

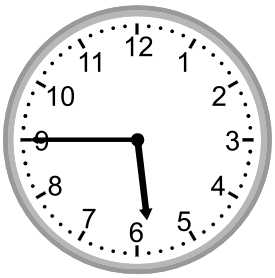

3.

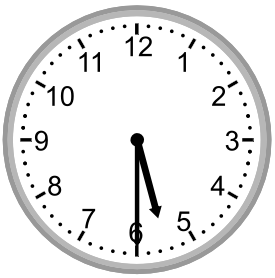

4.

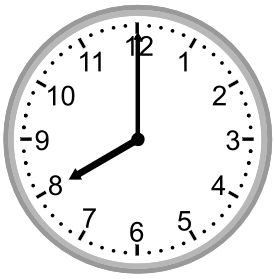

5.

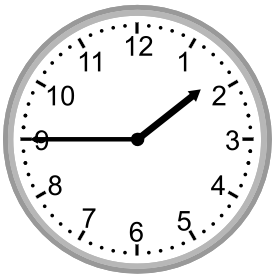

6.

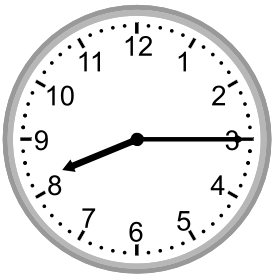

7.

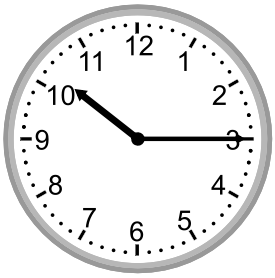

8.

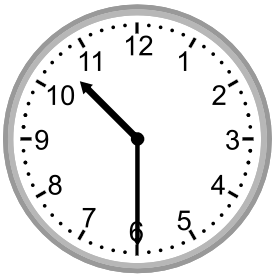

9.

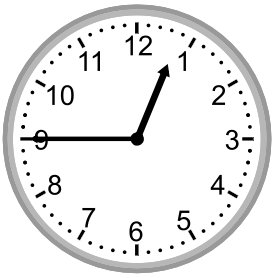

© www.k5learning.com

Telling time - quarter hours

Grade 2 Time Worksheet

Write the time below each clock.

1. 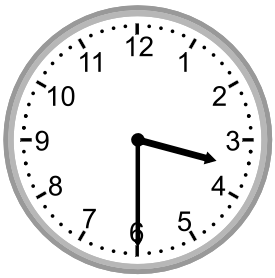

3:30

2. 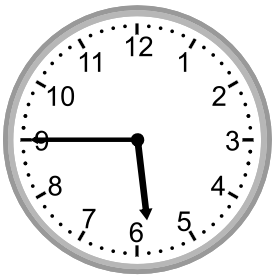

5:45

3. 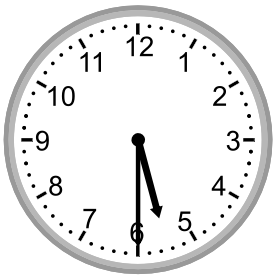

5:30

4. 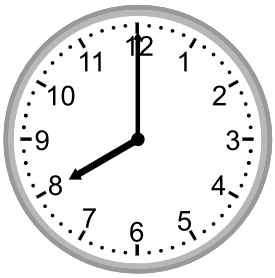

8:00

5. 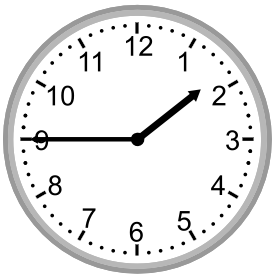

1:45

6. 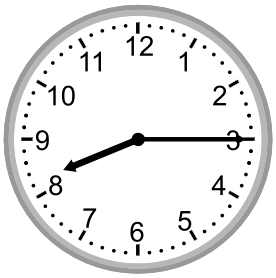

8:15

7. 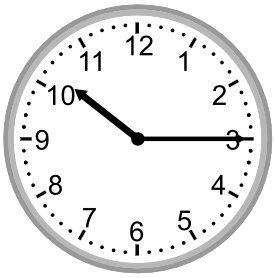

10:15

8. 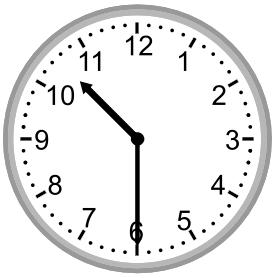

10:30

9. 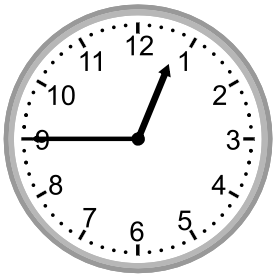

12:45

© www.k5learning.com