Telling time - quarter hours

Grade 2 Time Worksheet

Write the time below each clock.

1. 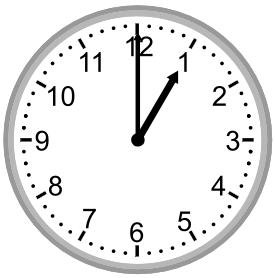

2. 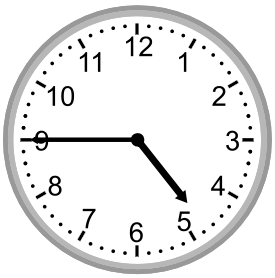

3. 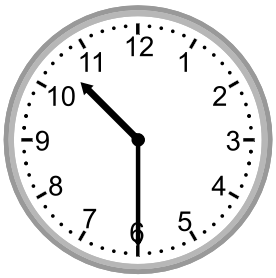

4. 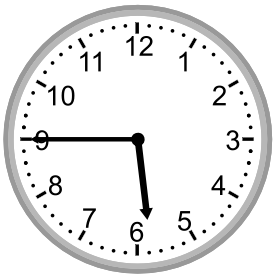

5. 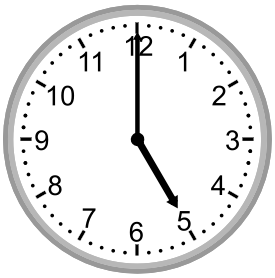

6. 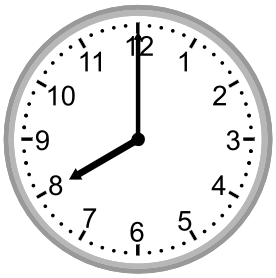

7. 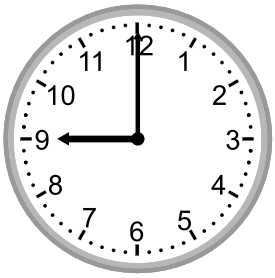

8. 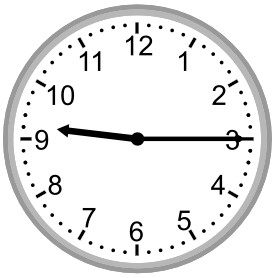

9. 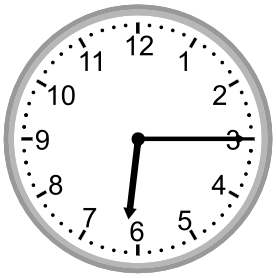

© www.k5learning.com

Telling time - quarter hours

Grade 2 Time Worksheet

Write the time below each clock.

1.

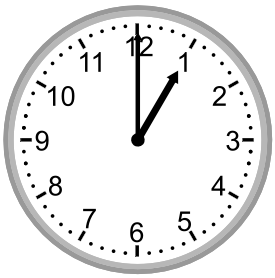

1:00

2.

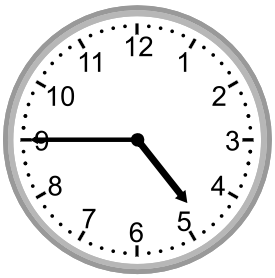

4:45

3.

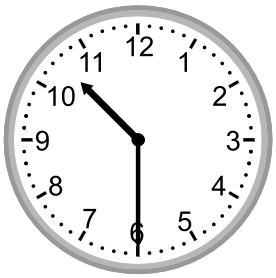

10:30

4.

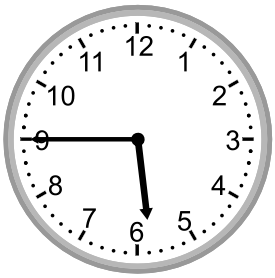

5:45

5.

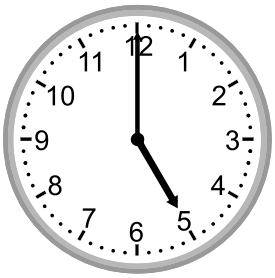

5:00

6.

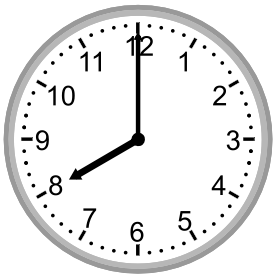

8:00

7.

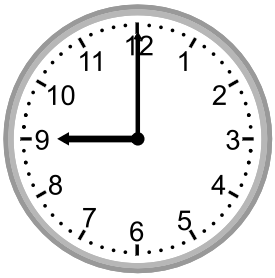

9:00

8.

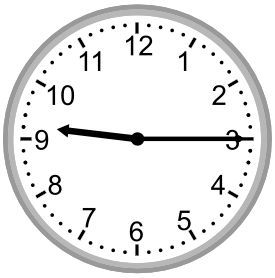

9:15

9.

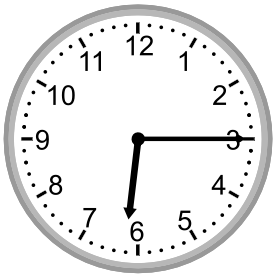

6:15

© www.k5learning.com