Telling time - half hours

Grade 2 Time Worksheet

Write the time below each clock.

1.

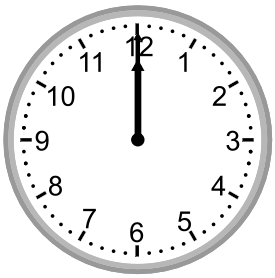

2.

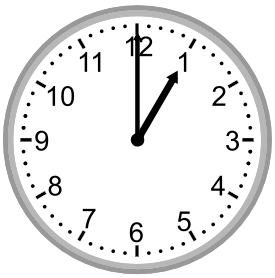

3.

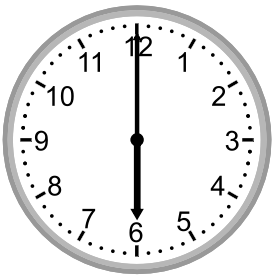

4.

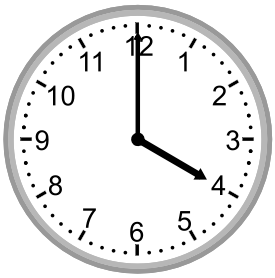

5.

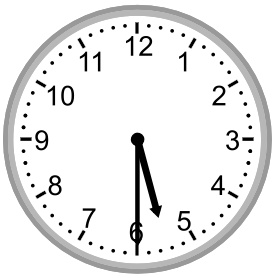

6.

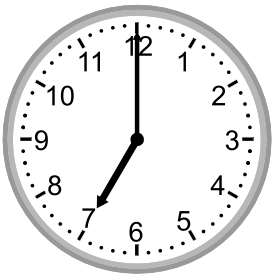

7.

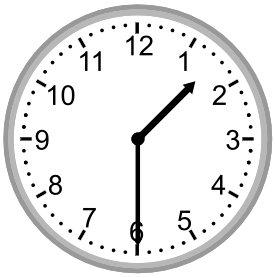

8.

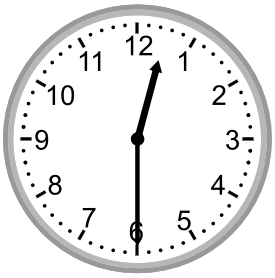

9.

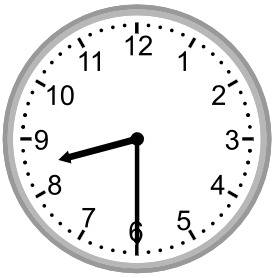

© www.k5learning.com

Telling time - half hours

Grade 2 Time Worksheet

Write the time below each clock.

1. 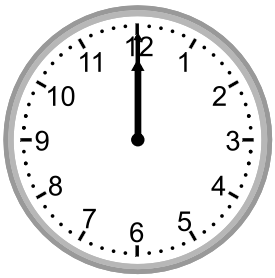

12:00

2. 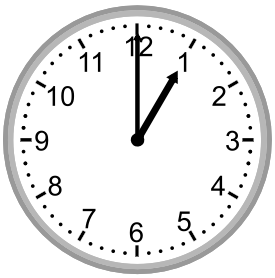

1:00

3. 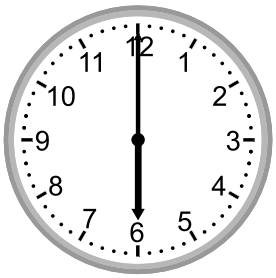

6:00

4. 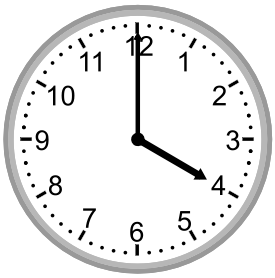

4:00

5. 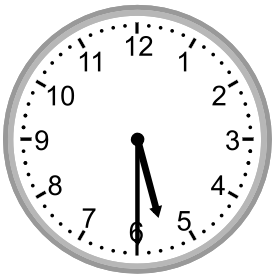

5:30

6. 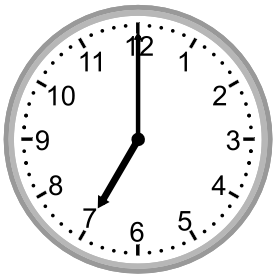

7:00

7. 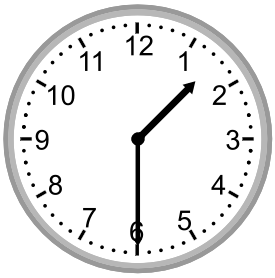

1:30

8. 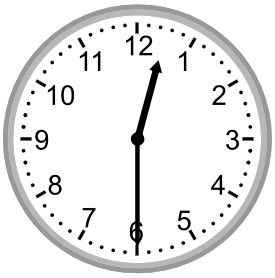

12:30

9. 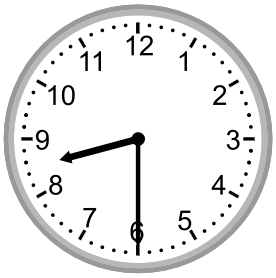

8:30

© www.k5learning.com