Telling time - half hours

Grade 2 Time Worksheet

Write the time below each clock.

1.

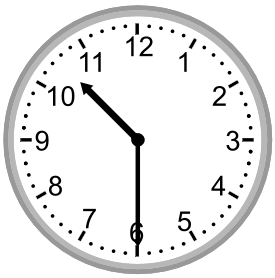

2.

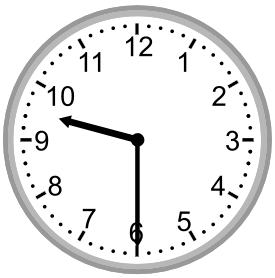

3.

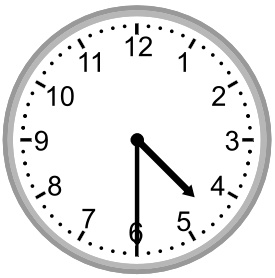

4.

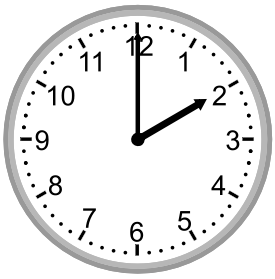

5.

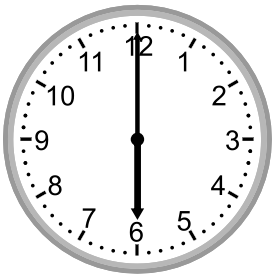

6.

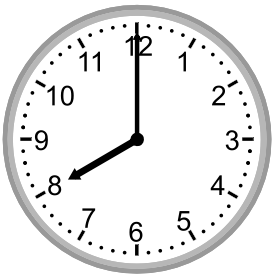

7.

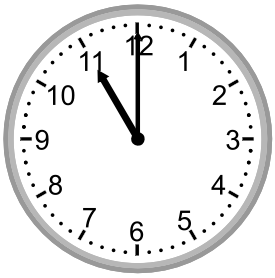

8.

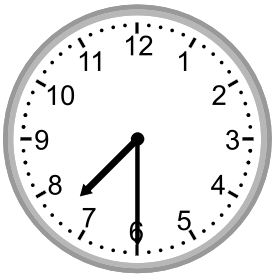

9.

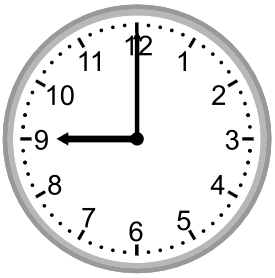

© www.k5learning.com

Telling time - half hours

Grade 2 Time Worksheet

Write the time below each clock.

1.

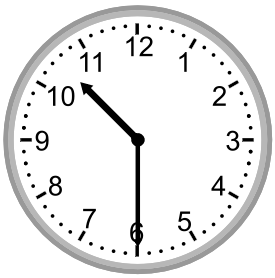

10:30

2.

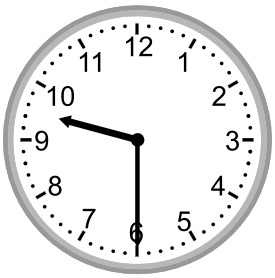

9:30

3.

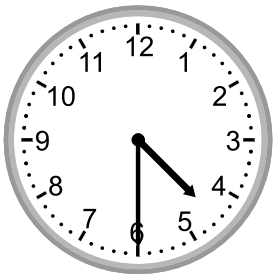

4:30

4.

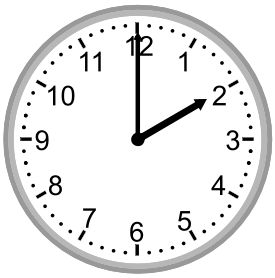

2:00

5.

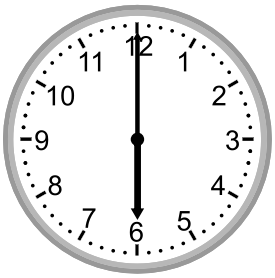

6:00

6.

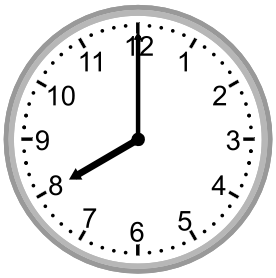

8:00

7.

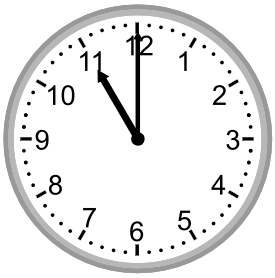

11:00

8.

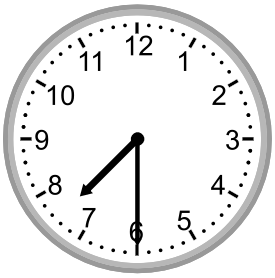

7:30

9.

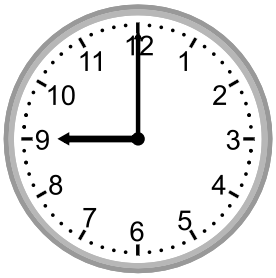

9:00

© www.k5learning.com