Counting Edges and Vertices

Grade 2 Geometry Worksheet

Fill in the following table.

Shape	Name	Number of Sides	Number of Vertices
	Triangle		
	Square		
	Rectangle		
	Trapezoid		
	Parallelogram		
	Pentagon		
	Hexagon		

Answers

Shape	Name	Number of Sides	Number of Vertices
	Triangle	**3**	**3**
	Square	**4**	**4**
	Rectangle	**4**	**4**
	Trapezoid	**4**	**4**
	Parallelogram	**4**	**4**
	Pentagon	**5**	**5**
	Hexagon	**6**	**6**