Drawing rectangles of a given area on a rectangular grid

Grade 2 Geometry Worksheet

Draw rectangles of the given area on the grid below.

Area = 5 square units	Area = 15 square units
Area = 9 square units	Area = 28 square units
Area = 21 square units	Area = 36 square units

© www.k5learning.com

Answers

Area = 5 square units 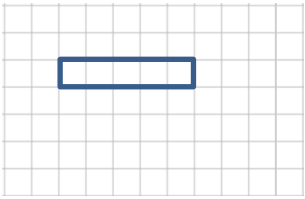 Or 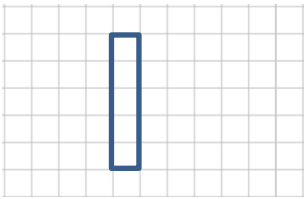	Area = 15 square units 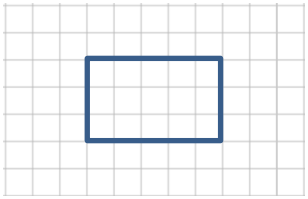 Or 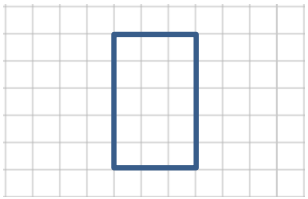
Area = 9 square units 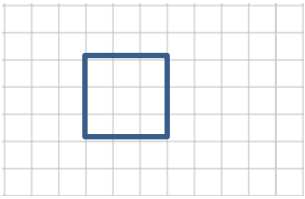 Or 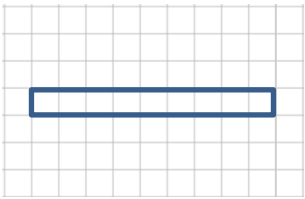	Area = 28 square units 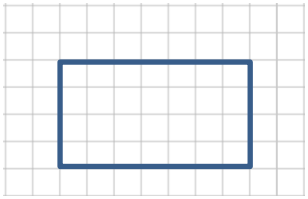 Or 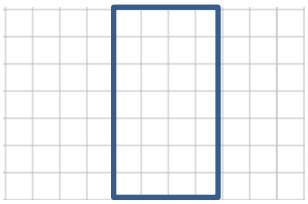
Area = 21 square units 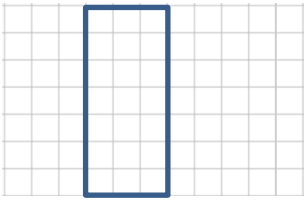 Or 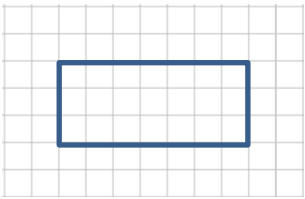	Area = 36 square units 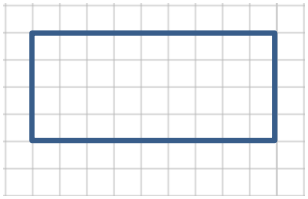