Parts of a set

Grade 2 Fractions Worksheet

Write the correct fractions for the questions.

What fraction of the circles are blue? 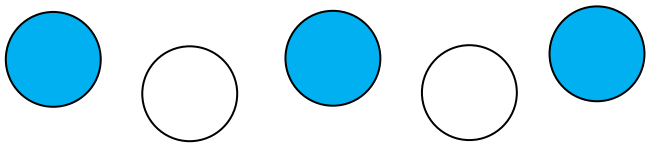	
What fraction of the stars are yellow? 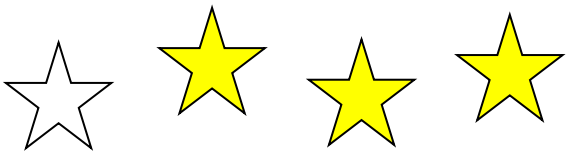	
What fraction of the trees are green? 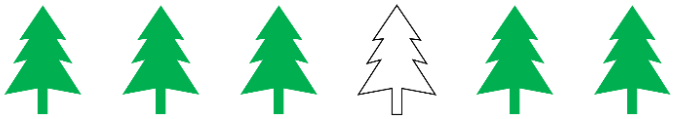	
What fraction of the flowers are white? 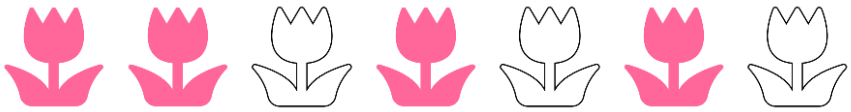	
What fraction of the houses are blue? 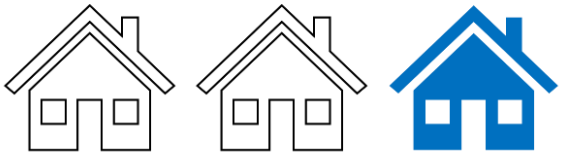	
What fraction of the ducks are white? 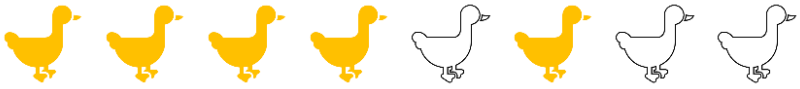	

Answers

What fraction of the circles are blue?	$\frac{3}{5}$
What fraction of the stars are yellow?	$\frac{3}{4}$
What fraction of the trees are green?	$\frac{5}{6}$
What fraction of the flowers are white?	$\frac{4}{7}$
What fraction of the houses are blue?	$\frac{1}{3}$
What fraction of the ducks are white?	$\frac{5}{8}$