Parts of a set

Grade 2 Fractions Worksheet

Write the correct fractions for the questions.

What fraction of the telephones are grey? 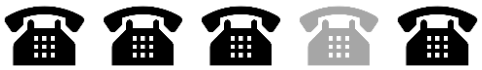	
What fraction of the owls are white? 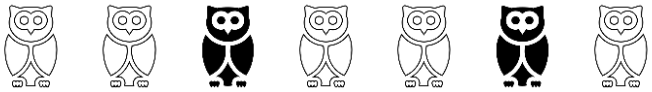	
What fraction of the clocks are blue? 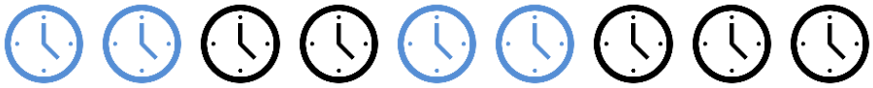	
What fraction of the shopping carts are red? 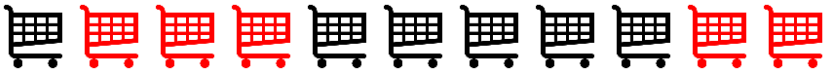	
What fraction of the presents are yellow? 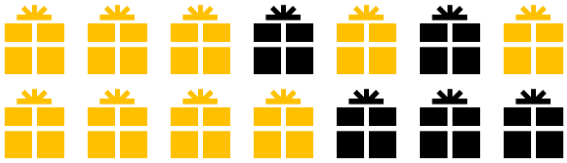	
What fraction of the cakes are orange? 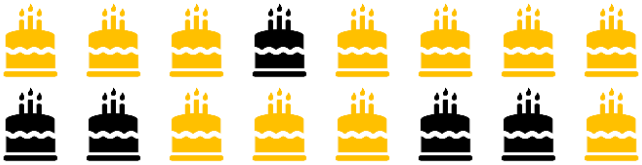	

Answers

What fraction of the telephones are grey? 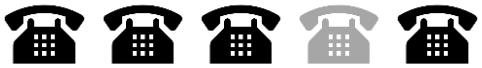	$\frac{1}{5}$
What fraction of the owls are white? 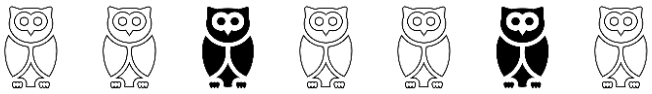	$\frac{5}{7}$
What fraction of the clocks are blue? 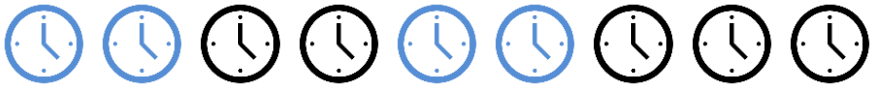	$\frac{4}{9}$
What fraction of the shopping carts are red? 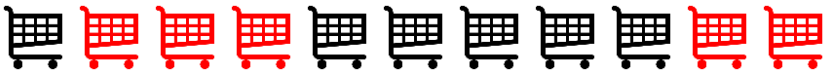	$\frac{5}{11}$
What fraction of the presents are yellow? 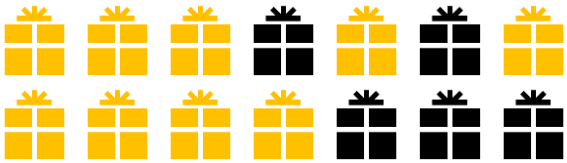	$\frac{9}{14}$
What fraction of the cakes are orange? 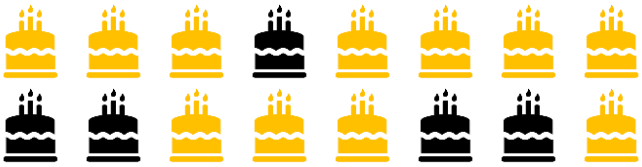	$\frac{11}{16}$