Parts of a set

Grade 2 Fractions Worksheet

Write the correct fractions for the questions.

What fraction of the envelopes are red? 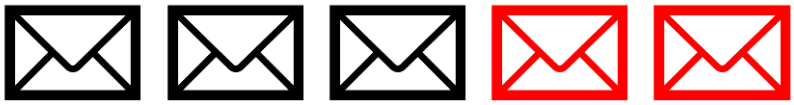	
What fraction of the puzzle pieces are blue? 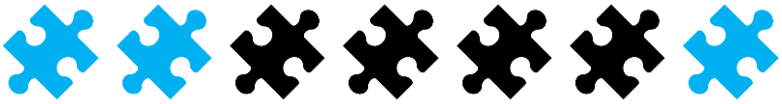	
What fraction of the bells are yellow? 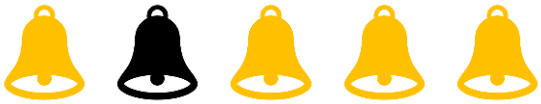	
What fraction of the guitars are brown? 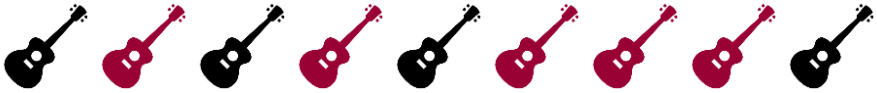	
What fraction of the piggy banks are pink? 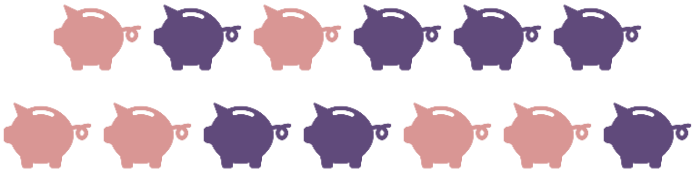	
What fraction of the cameras are black? 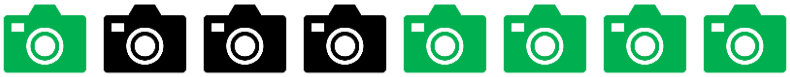	

Answers

What fraction of the envelopes are red? 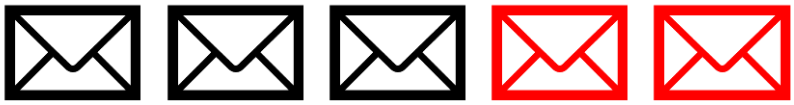	$\frac{2}{5}$
What fraction of the puzzle pieces are blue? 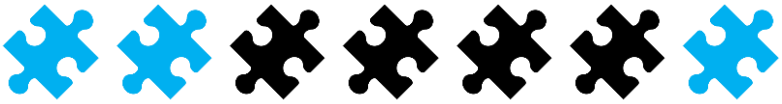	$\frac{3}{7}$
What fraction of the bells are yellow? 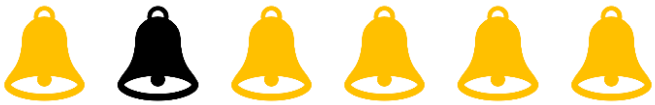	$\frac{5}{6}$
What fraction of the guitars are brown? 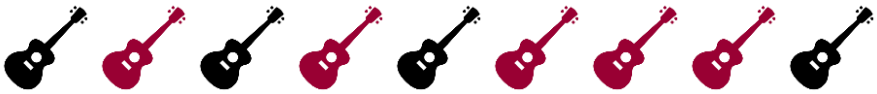	$\frac{5}{9}$
What fraction of the piggy banks are pink? 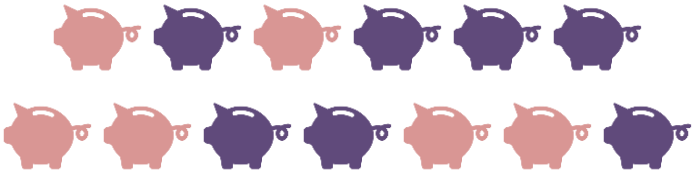	$\frac{6}{13}$
What fraction of the cameras are black? 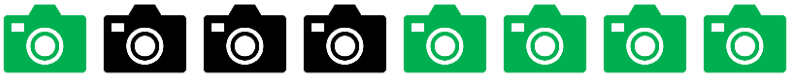	$\frac{3}{8}$