Identify halves, thirds, quarters, sixths and eighths

Grade 2 Fractions Worksheet

Write “Halves”, “Thirds”, “Quarters”, “Sixths” or “Eighths” under each shape.

Answers

Eighths	Quarters	Halves
Eighths	Thirds	Quarters
Halves	Quarters	Sixths
Sixths	Quarters	Thirds