Telling time - half hours

Grade 1 Time Worksheet

Write the time below each clock.

1.

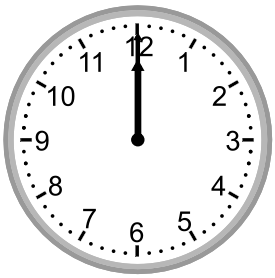

2.

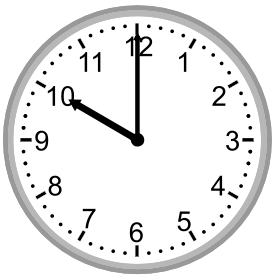

3.

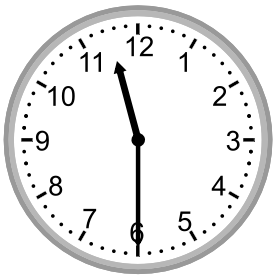

4.

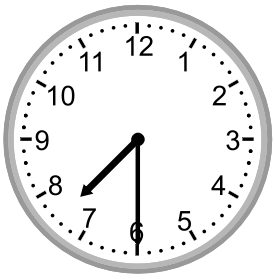

5.

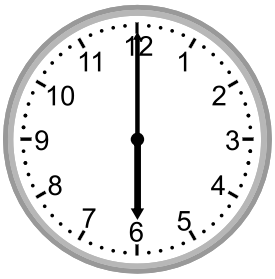

6.

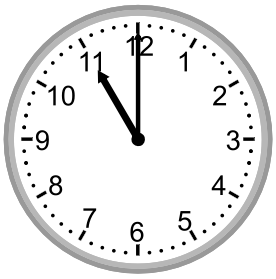

7.

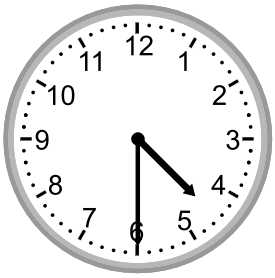

8.

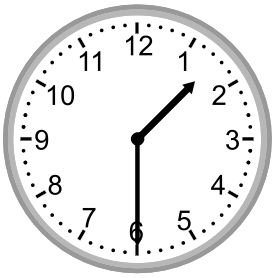

9.

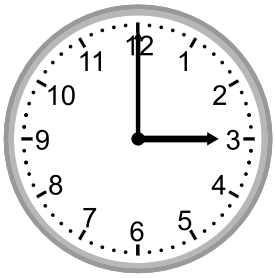

Telling time - half hours

Grade 1 Time Worksheet

Write the time below each clock.

1.

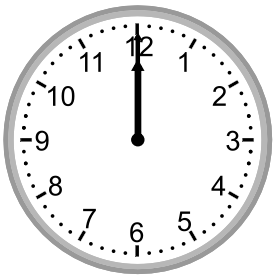

12:00

2.

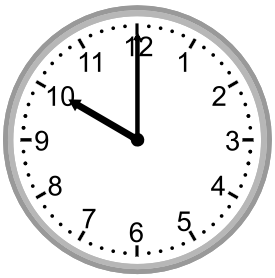

10:00

3.

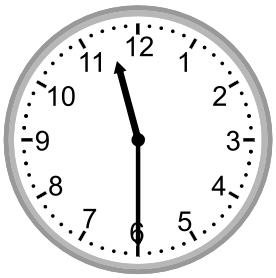

11:30

4.

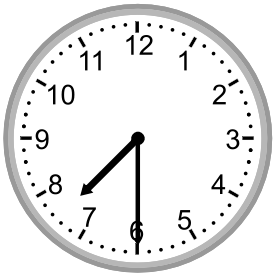

7:30

5.

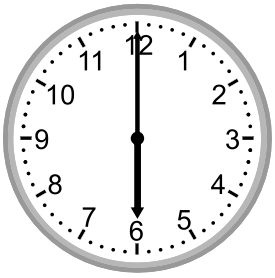

6:00

6.

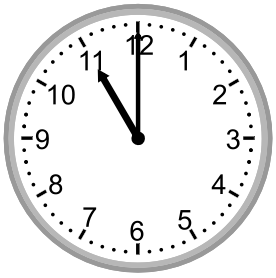

11:00

7.

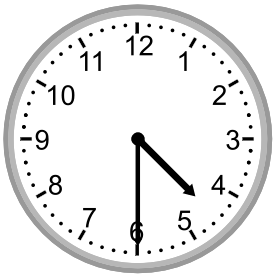

4:30

8.

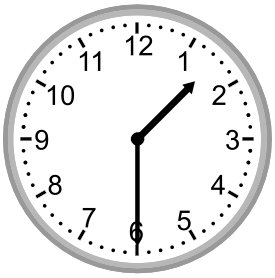

1:30

9.

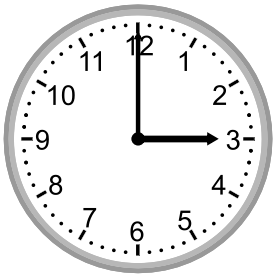

3:00