Telling time - half hours

Grade 1 Time Worksheet

Write the time below each clock.

1. 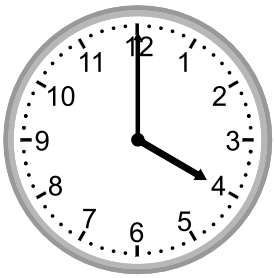

2. 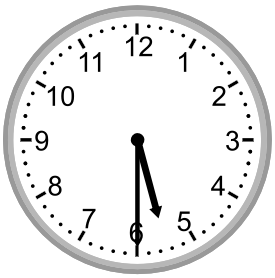

3. 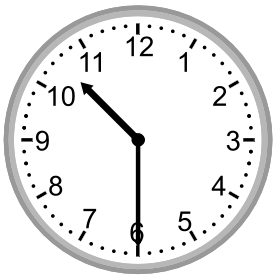

4. 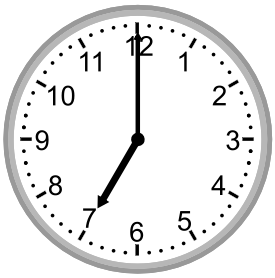

5. 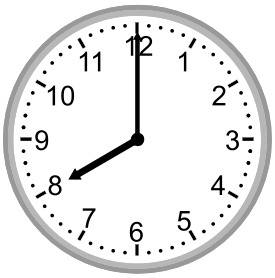

6. 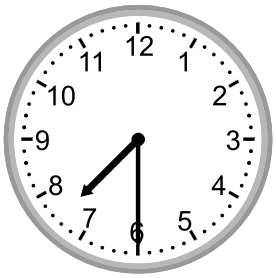

7. 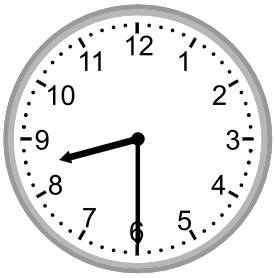

8. 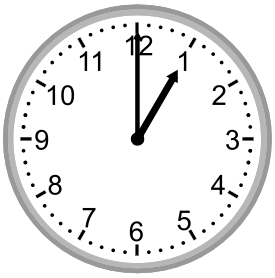

9. 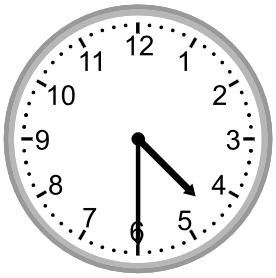

Telling time - half hours

Grade 1 Time Worksheet

Write the time below each clock.

1.

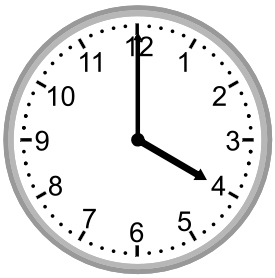

4:00

2.

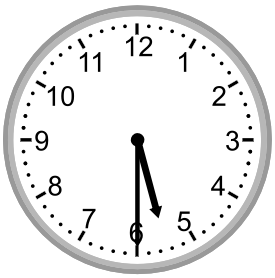

5:30

3.

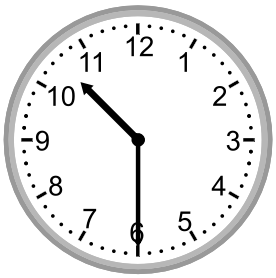

10:30

4.

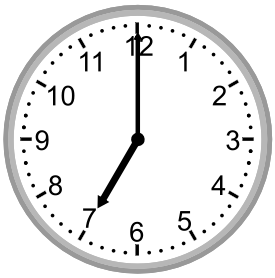

7:00

5.

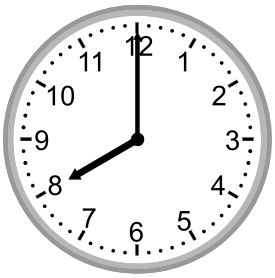

8:00

6.

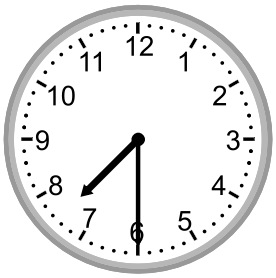

7:30

7.

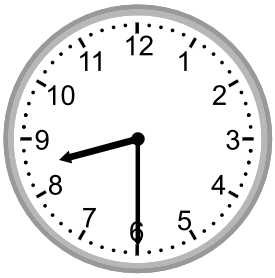

8:30

8.

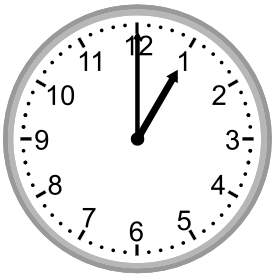

1:00

9.

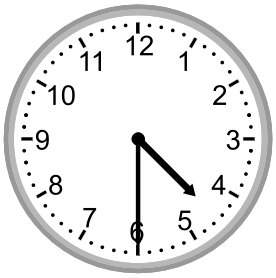

4:30