Identifying coins and their values

Grade 1 Money Worksheet

Draw a line to match each coin with its value.

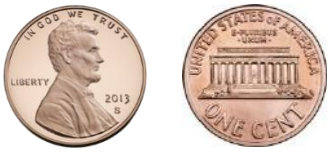

10¢

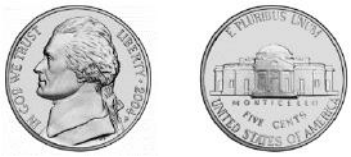

25¢

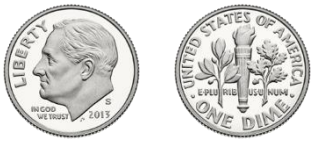

5¢

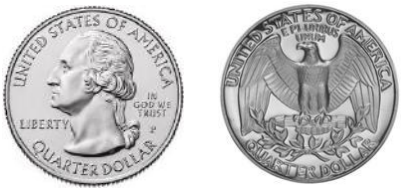

1¢

Draw the 4 coins in order from least valuable to most valuable.

© www.k5learning.com

Answers

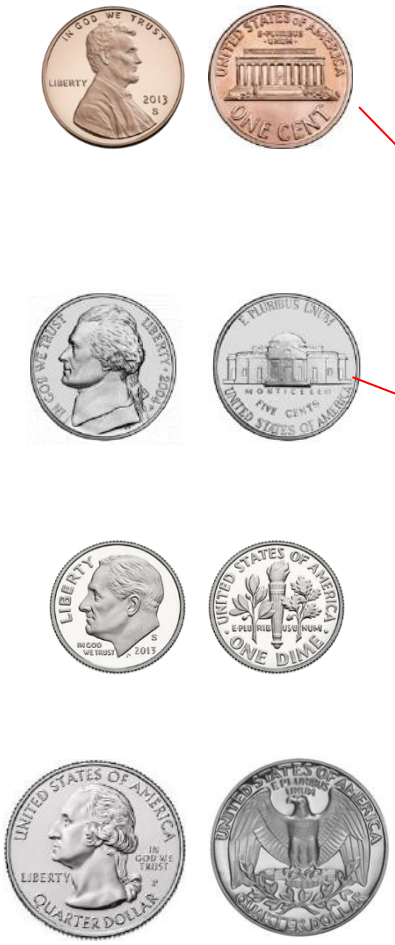

10¢

25¢

5¢

1¢

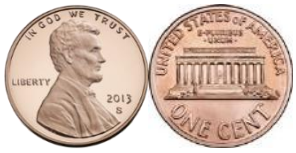	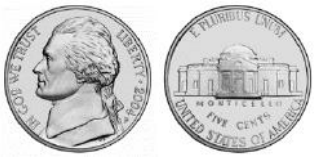	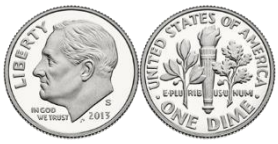	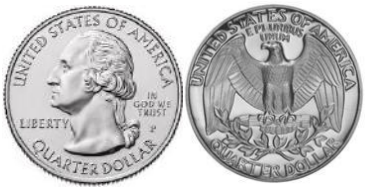
1¢	5¢	10¢	25¢

© www.k5learning.com