Comparing the weight of two objects

Grade 1 Measurement Worksheet

Circle the objects that weigh more.

Plane	Dump Truck	Man	Bird

Calendar	Paper clip	Notebook	Tree

Circle the objects that weigh less.

Bed	Lamp	Jacket	Fridge

Juice Box	Backpack	Mug	Desk

© www.k5learning.com

Answers

Circle the objects that weigh more.

Plane	Dump Truck	Man	Bird

Calendar	Paper clip	Notebook	Tree

Circle the objects that weigh less.

Bed	Lamp	Jacket	Fridge

Juice Box	Backpack	Mug	Desk

© www.k5learning.com