Taller / Shorter

Grade 1 Measurement Worksheet

Look at the pictures in the boxes. Answer the question by circling the correct picture.

Which is taller?	Which is shorter?
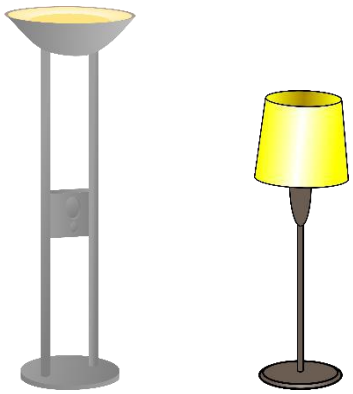	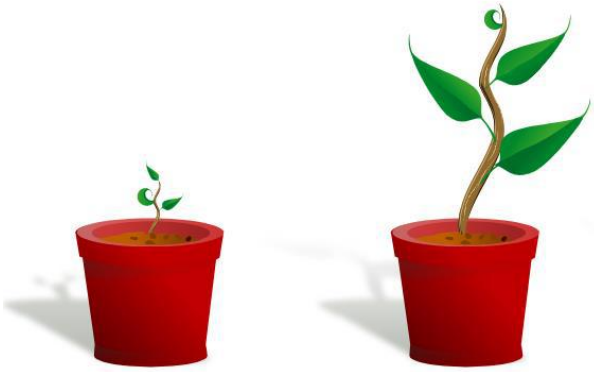
Which is shorter?	**Which is taller?**
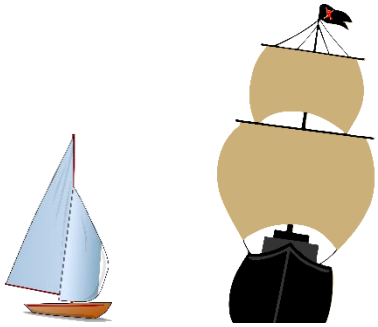	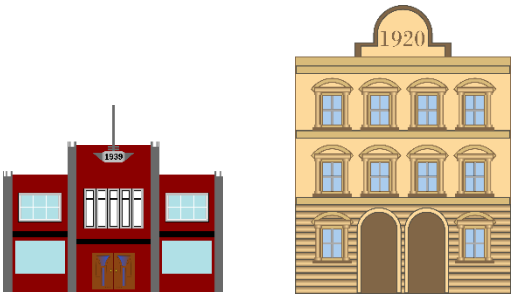
Which is taller?	**Which is shorter?**
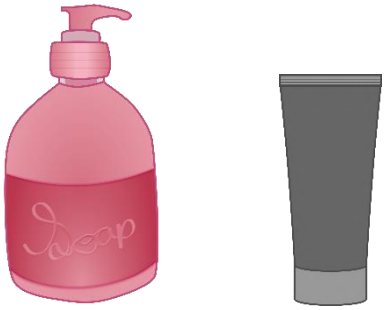	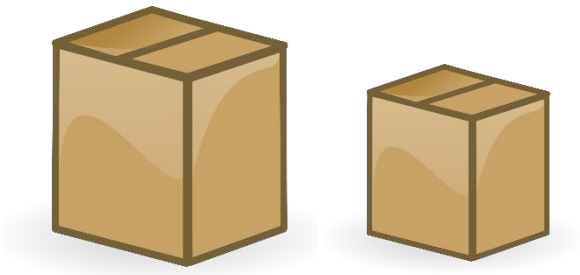

© www.k5learning.com

Answers

Which is taller?	Which is shorter?
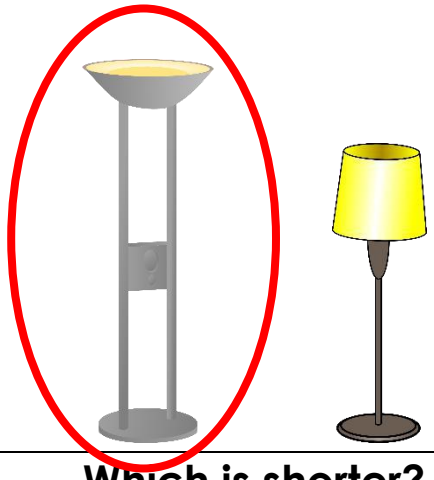	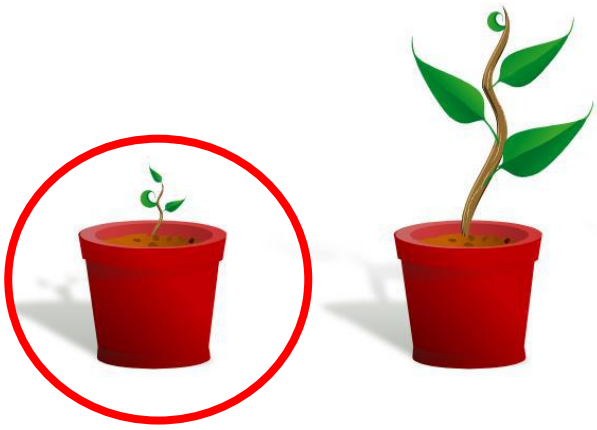
Which is shorter?	**Which is taller?**
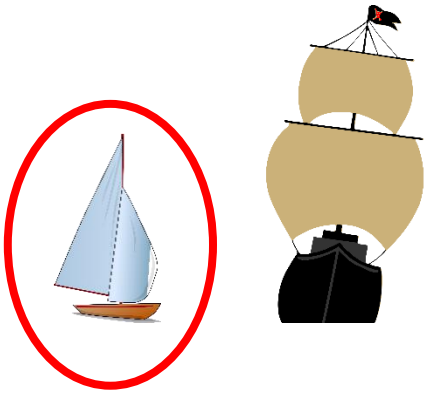	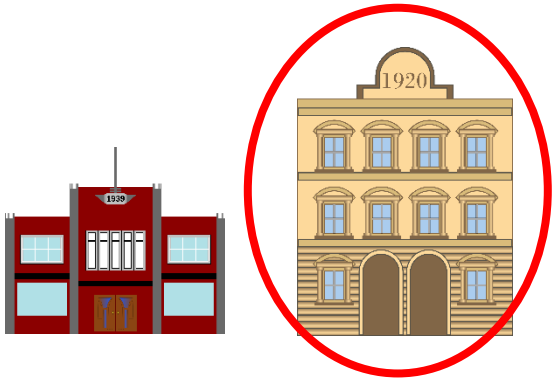
Which is taller?	**Which is shorter?**
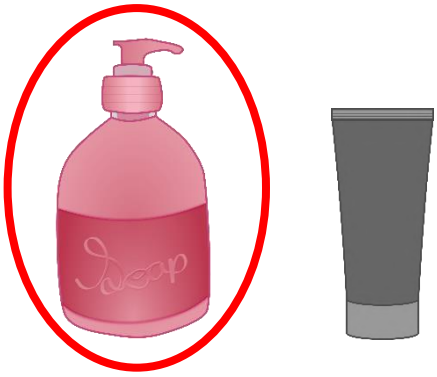	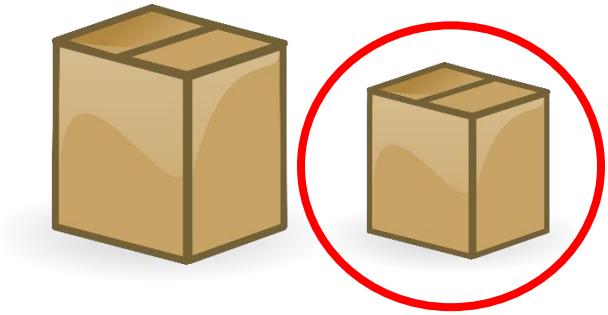

© www.k5learning.com