Order the lengths of 3 objects

Grade 1 Measurement Worksheet

In each row, write "shortest" under the shortest item and "longest" under the longest item.

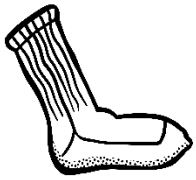	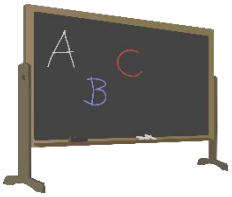	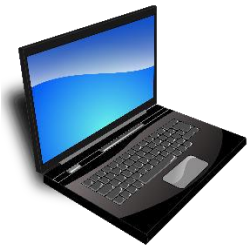
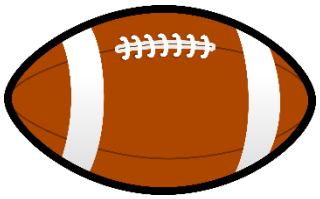	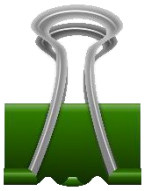	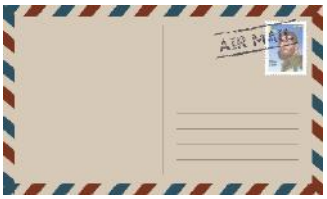
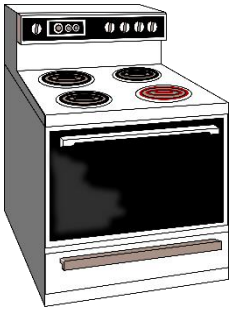	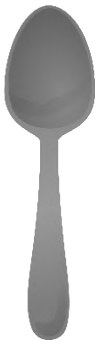	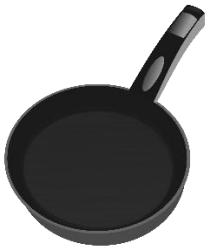

© www.k5learning.com

Answers

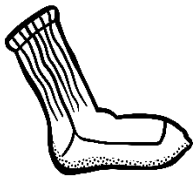	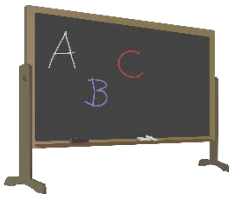	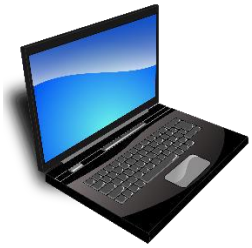
shortest	longest	
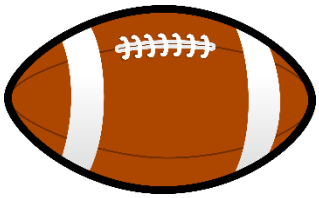	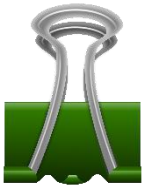	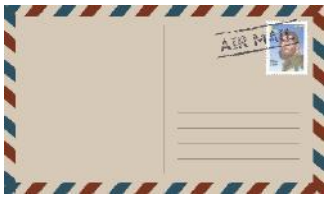
longest	shortest	
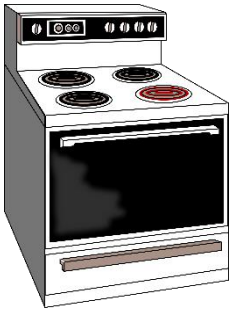	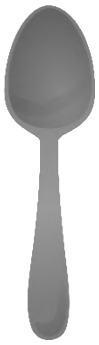	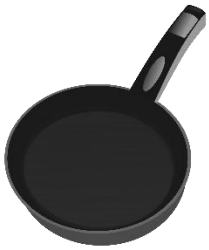
longest	shortest	

© www.k5learning.com