Longer / Shorter

Grade 1 Measurement Worksheet

Look at the pictures in the boxes. Answer the question by circling the correct picture.

Which is longer? 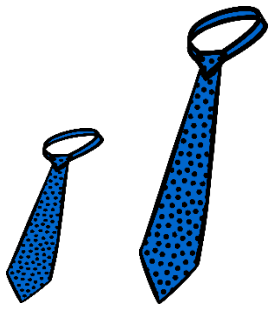	**Which is shorter?** 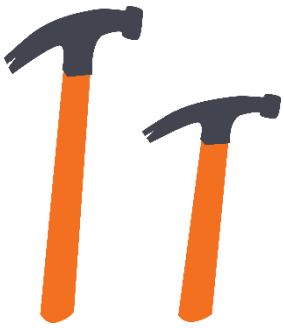
Which is shorter? 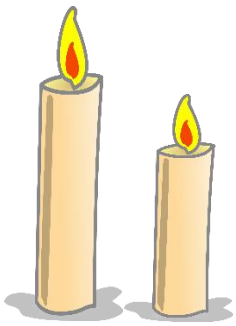	**Which is longer?** 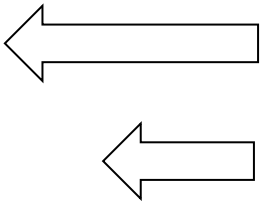
Which is longer? 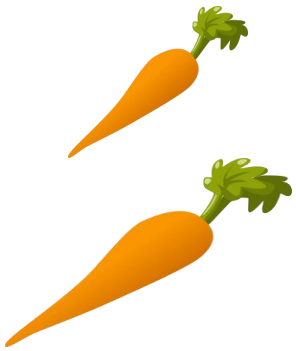	**Which is shorter?** 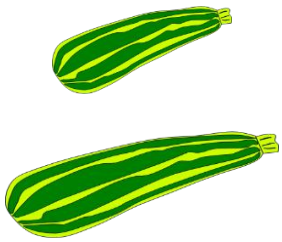

Answers

Which is longer? 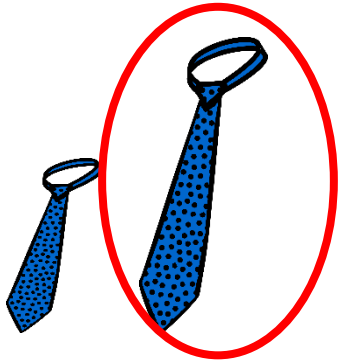	**Which is shorter?** 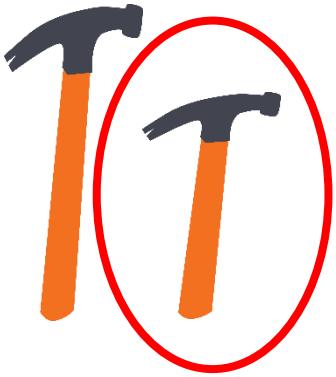
Which is shorter? 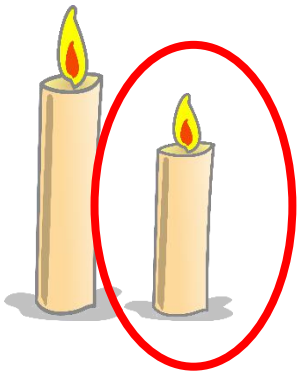	**Which is longer?** 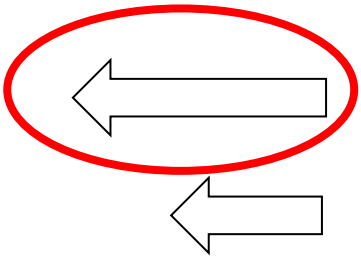
Which is longer? 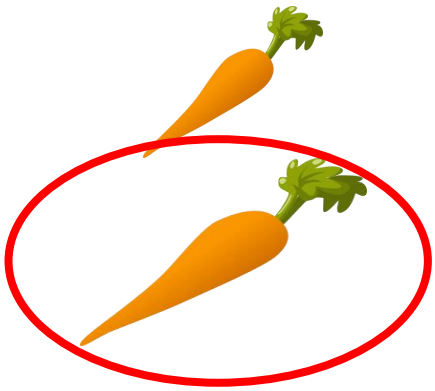	**Which is shorter?** 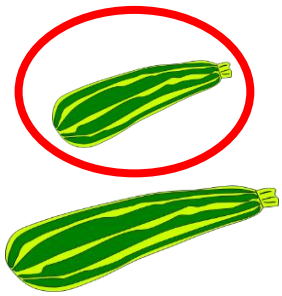