Longer / Shorter

Grade 1 Measurement Worksheet

Look at the pictures in the boxes. Answer the question by circling the correct picture.

Which is longer?	Which is shorter?
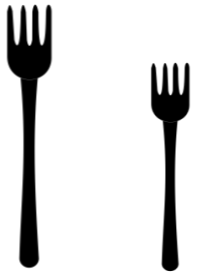	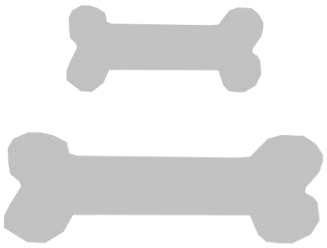
Which is shorter?	**Which is longer?**
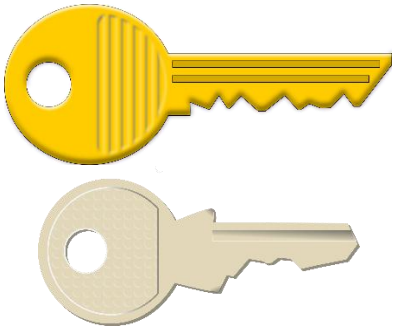	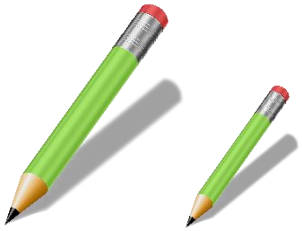
Which is longer?	**Which is shorter?**
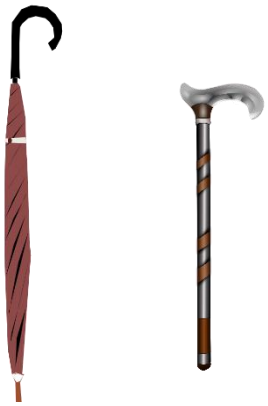	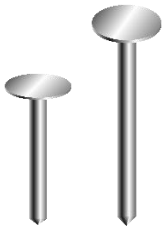

Answers

Which is longer?	Which is shorter?
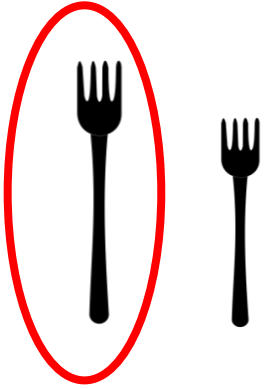	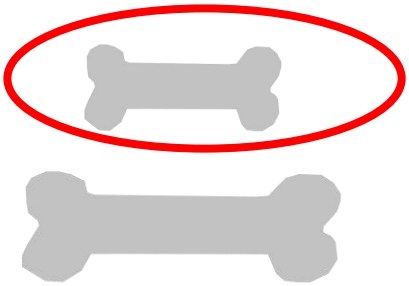
Which is shorter?	**Which is longer?**
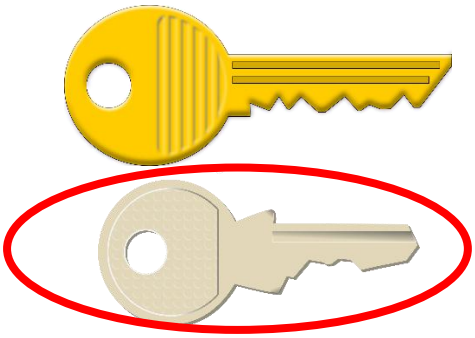	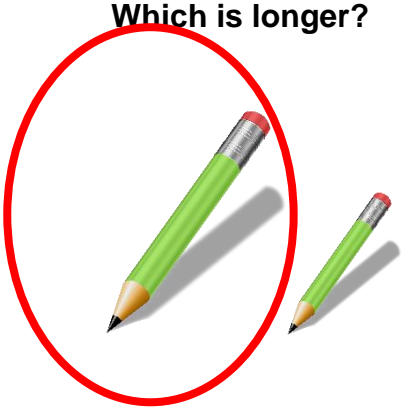
Which is longer?	**Which is shorter?**
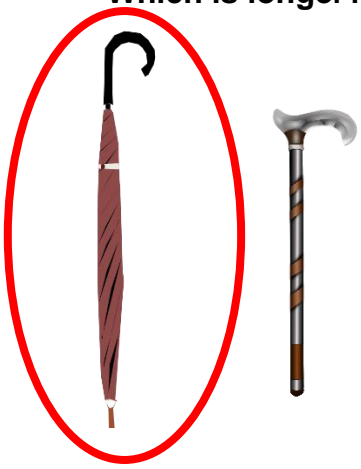	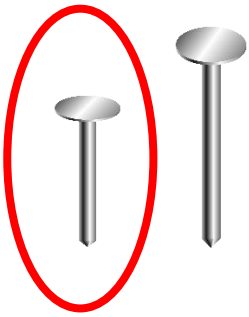