Comparing lengths using inches

Grade 1 Measurement Worksheet

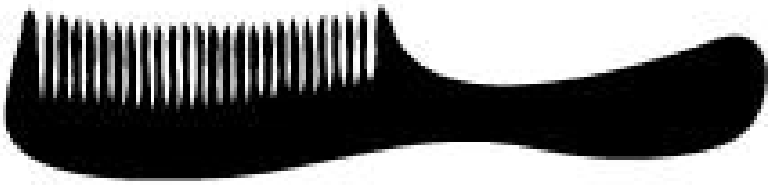

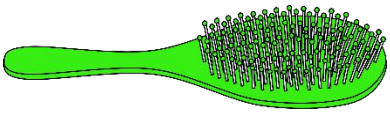

Measure the following objects and circle the longer object.

Length: _____ inches

Length: _____ inches

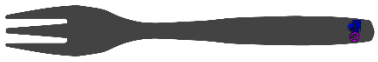

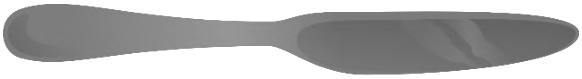

Length: _____ inches

Length: _____ inches

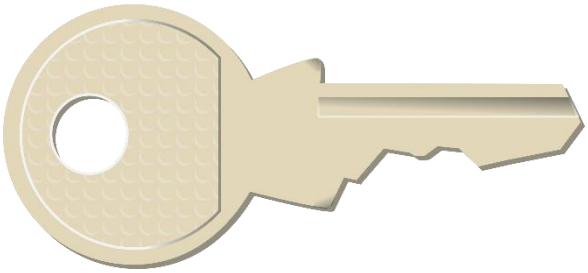

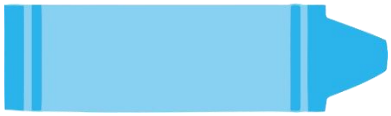

Length: _____ inches

Length: _____ inches

Answers

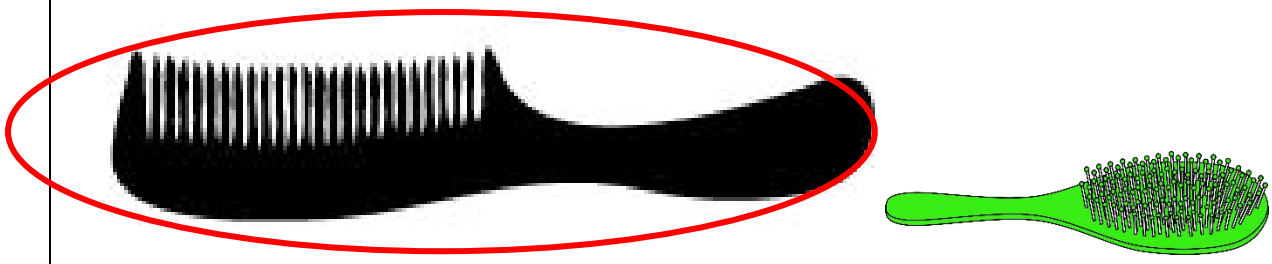

Length: 4 inches Length: 2 inches

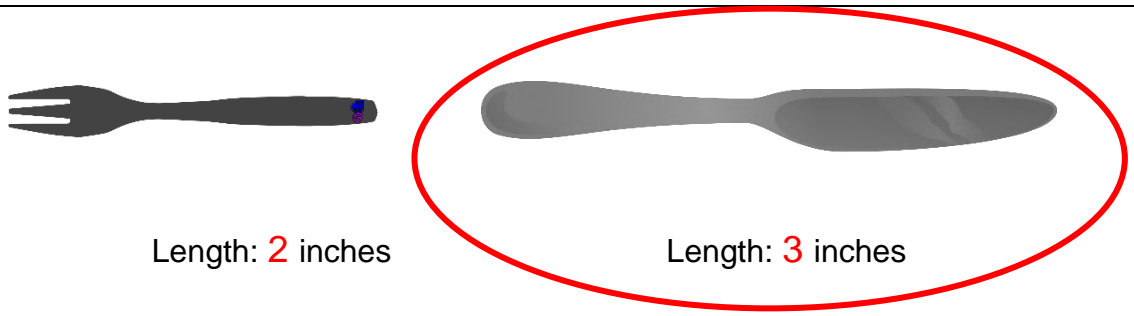

Length: 2 inches Length: 3 inches

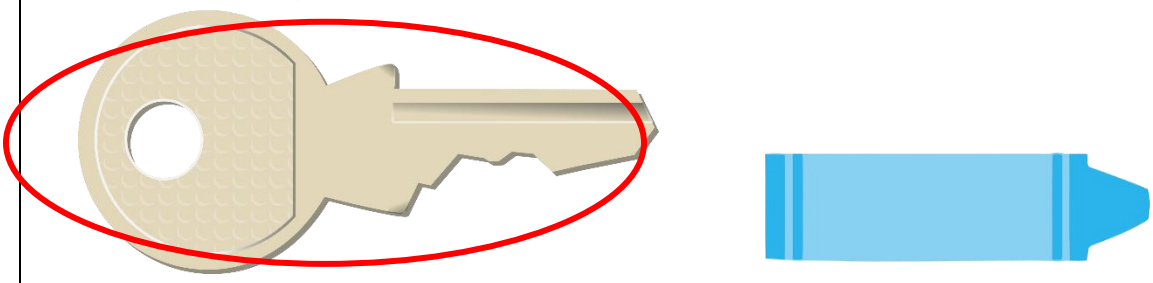

Length: 3 inches Length: 2 inches