Comparing lengths using inches

Grade 1 Measurement Worksheet

Measure the following objects and circle the longer object.

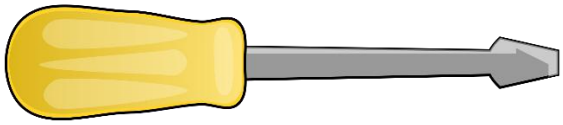

Length: _____ inches

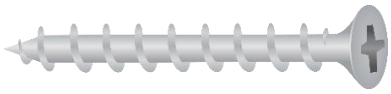

Length: _____ inches

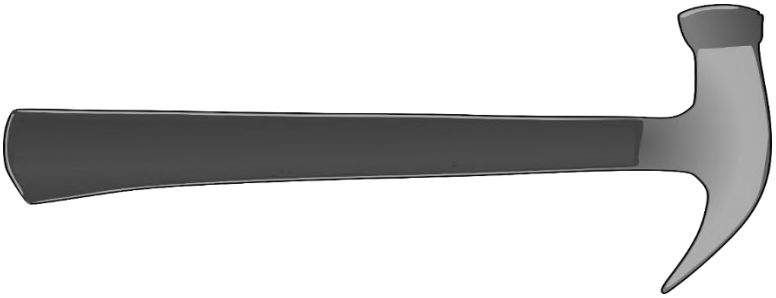

Length: _____ inches

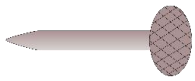

Length: _____ inches

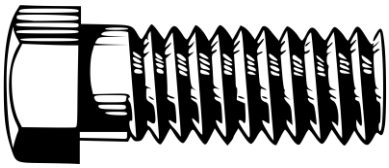

Length: _____ inches

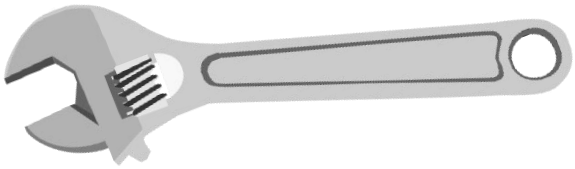

Length: _____ inches

Answers

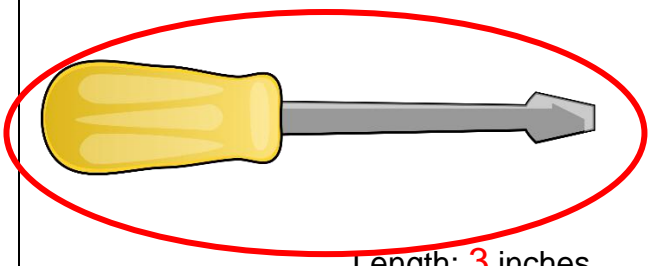

Length: 3 inches

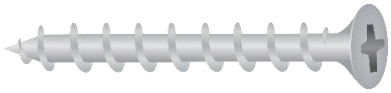

Length: 2 inches

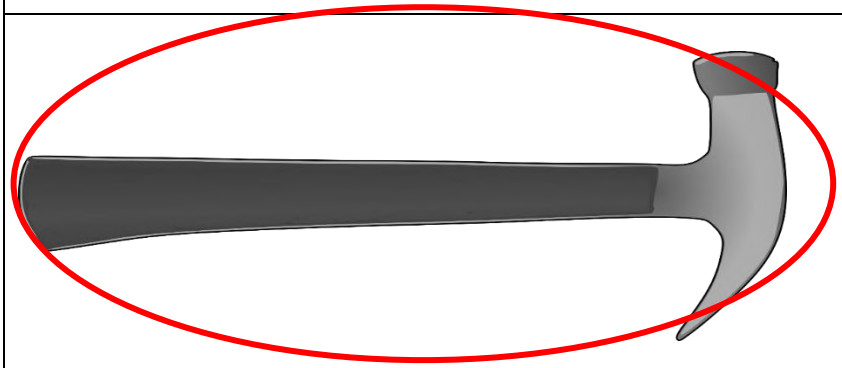

Length: 4 inches

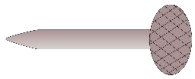

Length: 1 inches

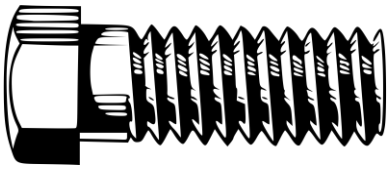

Length: 2 inches

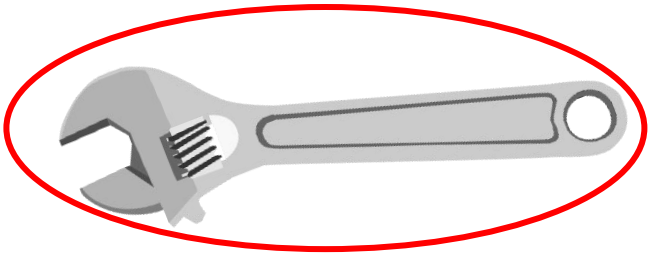

Length: 3 inches