# Scaling 2-D shapes

## Grade 1 Geometry Worksheet

Draw 3 more squares by making the first square bigger or smaller.

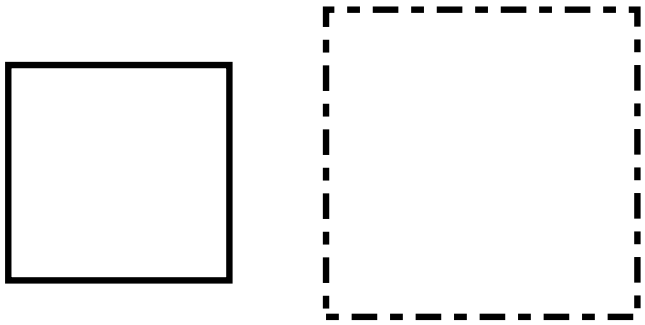

Draw 3 more ovals by making the first oval bigger or smaller.

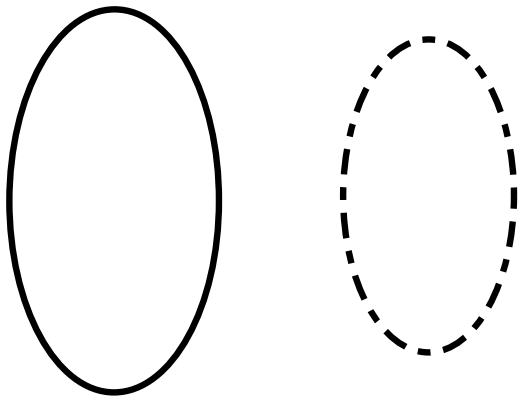

Draw 3 more diamonds by making the first diamond  bigger or smaller.

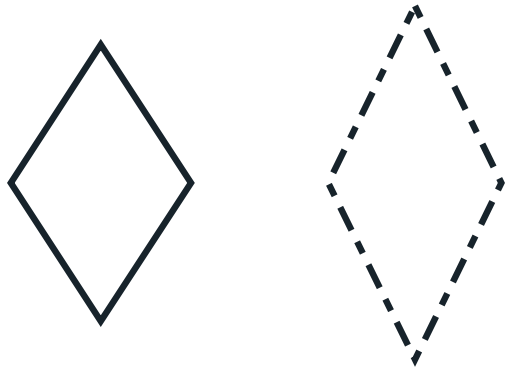


© www.k5learning.com

# Scaling 2-D shapes

## Grade 1 Geometry Worksheet

Draw 3 more squares by making the first square bigger or smaller.

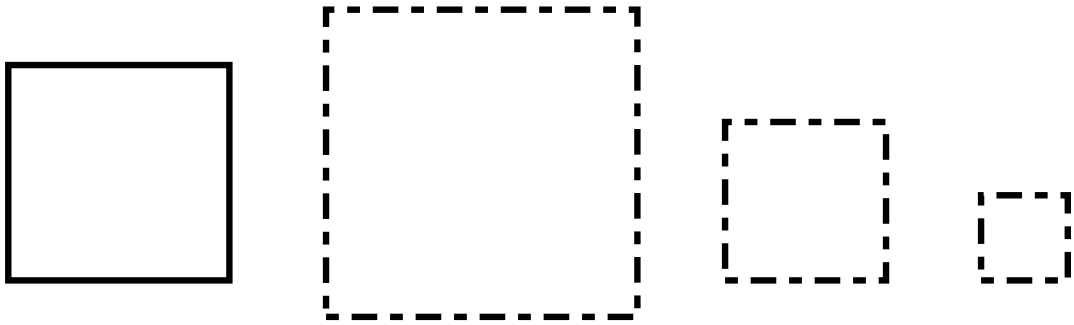

Draw 3 more ovals by making the first oval bigger or smaller.

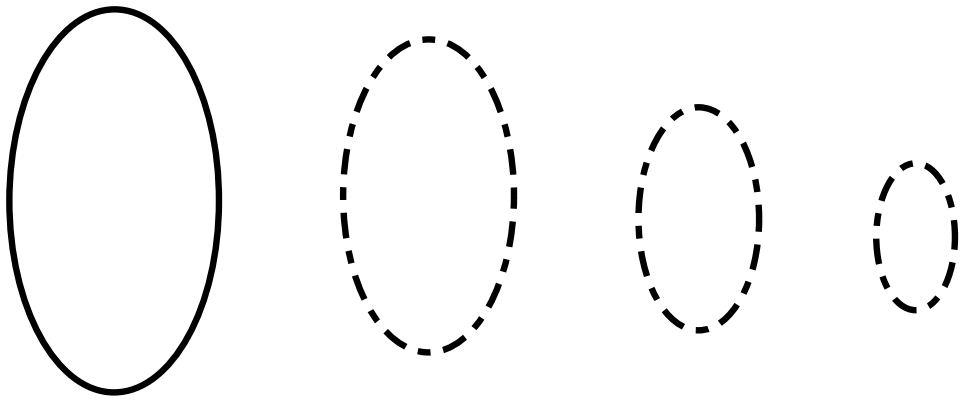

Draw 3 more diamonds by making the first diamond  bigger or smaller.

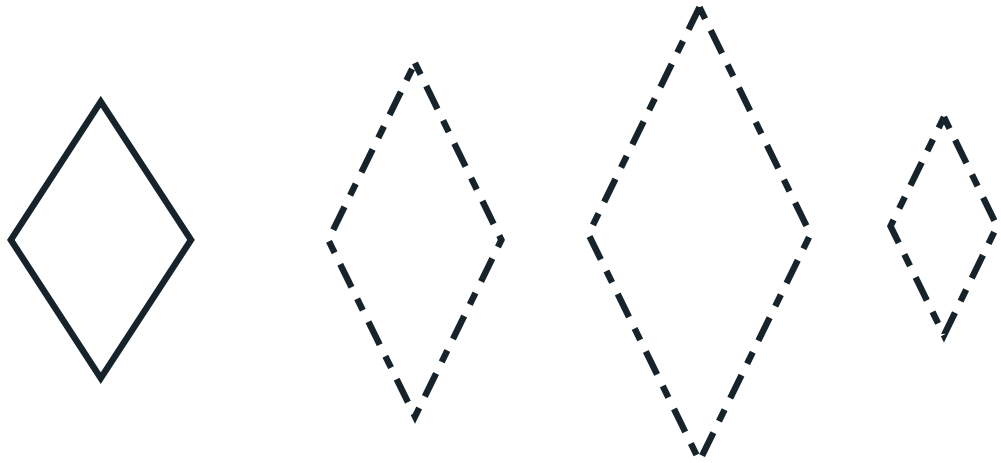


© www.k5learning.com