Elapsed time - whole hours

Grade 1 Time Worksheet

Draw the clock hands to show the time it will be after the number of hours given.

1.

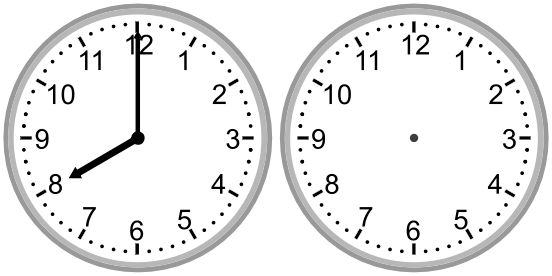

What time will it be in 1 hour?

2.

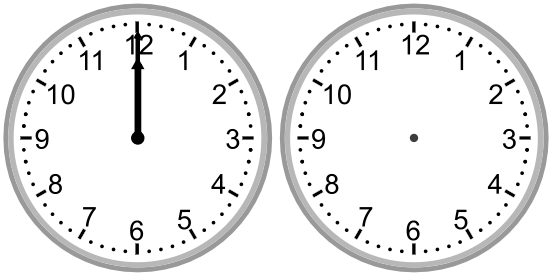

What time will it be in 5 hours?

3.

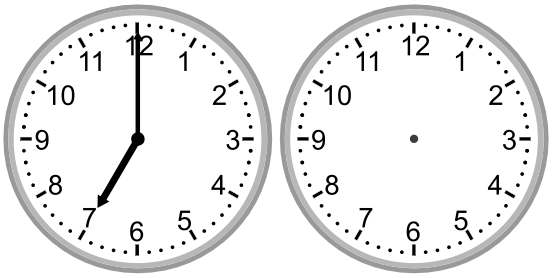

What time will it be in 5 hours?

4.

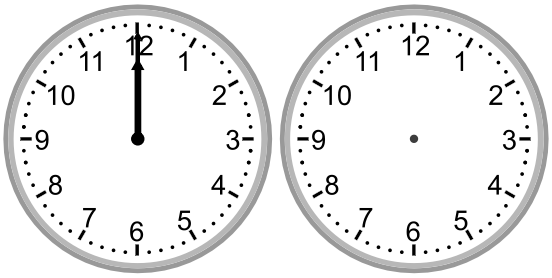

What time will it be in 4 hours?

5.

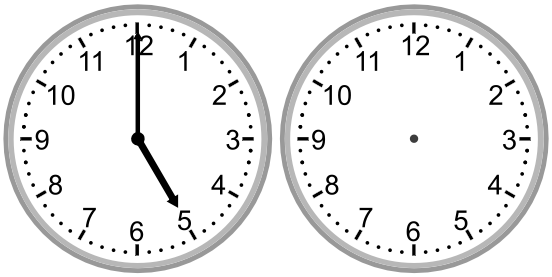

What time will it be in 4 hours?

6.

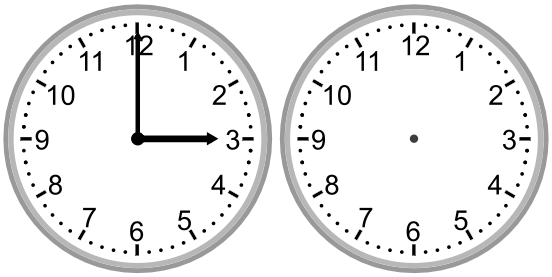

What time will it be in 2 hours?

© www.k5learning.com

Elapsed time - whole hours

Grade 1 Time Worksheet

Answers:

1.

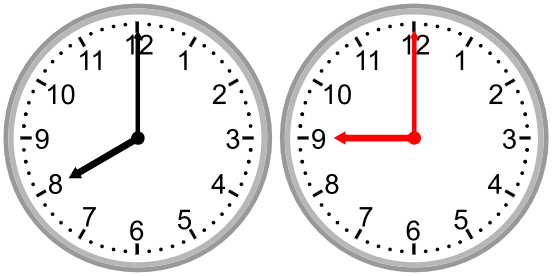

What time will it be in 1 hour?

2.

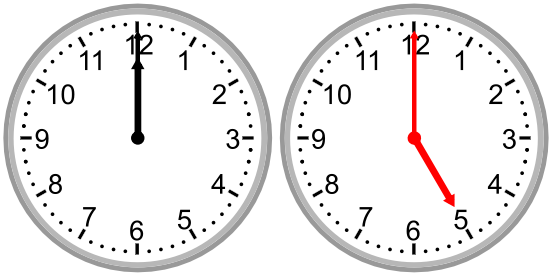

What time will it be in 5 hours?

3.

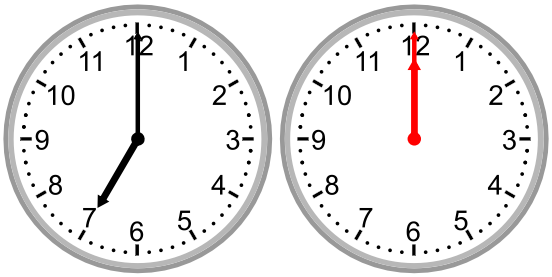

What time will it be in 5 hours?

4.

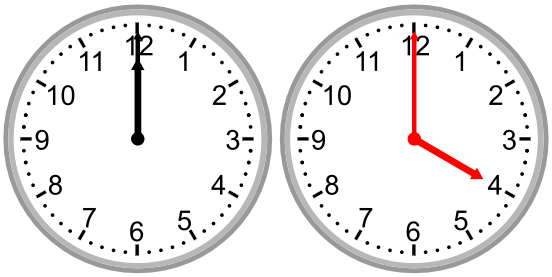

What time will it be in 4 hours?

5.

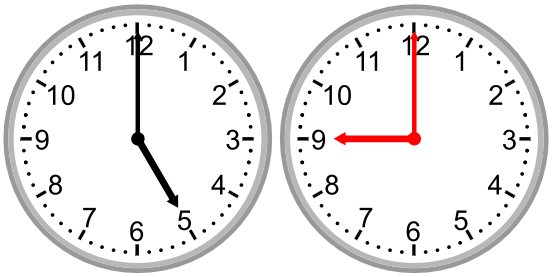

What time will it be in 4 hours?

6.

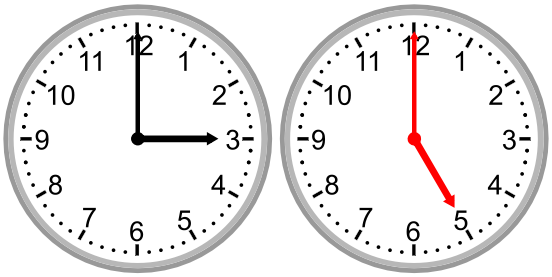

What time will it be in 2 hours?

© www.k5learning.com