Count and draw tally marks

Data and Graphing Worksheet

Count the tally marks and write the number.

Tally marks	Number
𝍸 𝍸 𝍸 𝍸	
𝍸 𝍸 𝍸 𝍸 IIII	
𝍸 𝍸 𝍸 IIII	
𝍸 𝍸 𝍸 𝍸 𝍸 II	

Draw tally marks for each number.

Tally marks	Number
	16
	28
	21
	18

© www.k5learning.com

Answers

Tally marks	Number
𝍸 𝍸 𝍸 𝍸	20
𝍸 𝍸 𝍸 𝍸 𝍷	24
𝍸 𝍸 𝍸 𝍷	19
𝍸 𝍸 𝍸 𝍸 𝍸 𝍷 𝍷	27

Tally marks	Number
𝍸 𝍸 𝍸 𝍷	16
𝍸 𝍸 𝍸 𝍸 𝍸 𝍷 𝍷 𝍷	28
𝍸 𝍸 𝍸 𝍸 𝍷	21
𝍸 𝍸 𝍸 𝍷 𝍷 𝍷	18

© www.k5learning.com