Creating groups of 10

Grade 1 Base Ten Blocks Worksheet

Draw loops around sets of 10 blocks.

Redraw the blocks as sets of ten. Write the number.

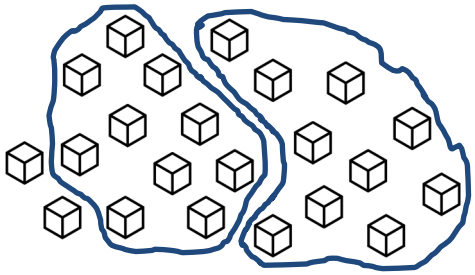	=	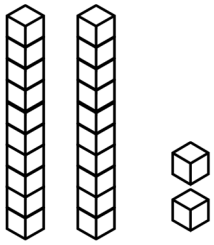	=	22
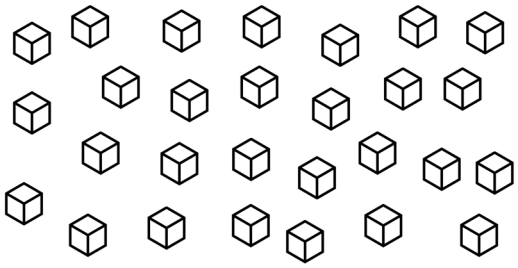	=		=	____
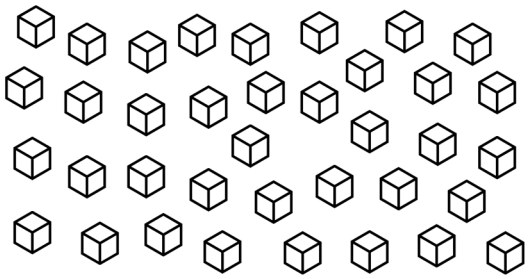	=		=	____
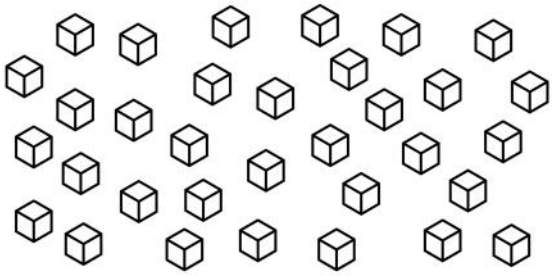	=		=	____
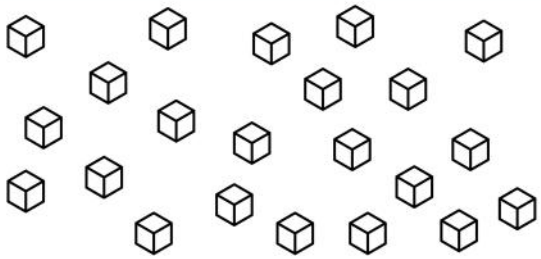	=		=	____

© www.k5learning.com