Counting tens and ones

Grade 1 Base Ten Blocks Worksheet

Find the total number of blocks.

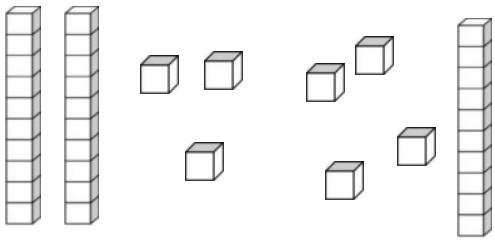

= ___ tens + ___ ones = _____

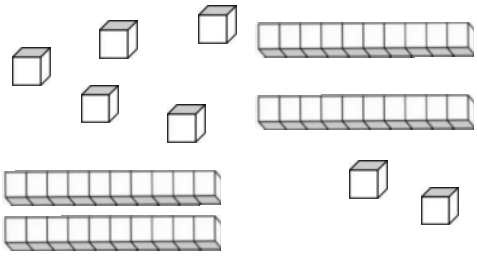

= ___ tens + ___ ones = _____

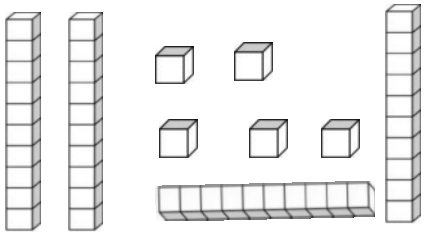

= ___ tens + ___ ones = _____

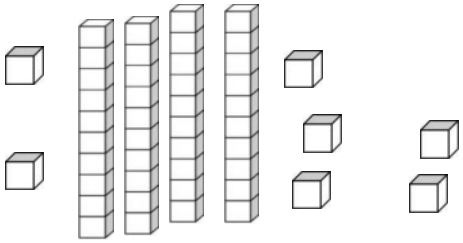

= ___ tens + ___ ones = _____

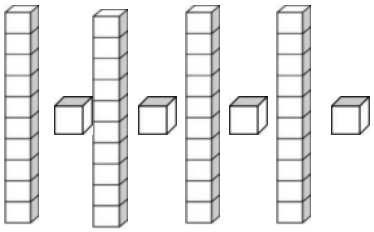

= ___ tens + ___ ones = _____

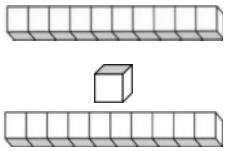

= ___ tens + ___ ones = _____