Subtract ice cream

Kindergarten Subtraction Worksheet

Some ice creams taken away. Draw the ones that are left.

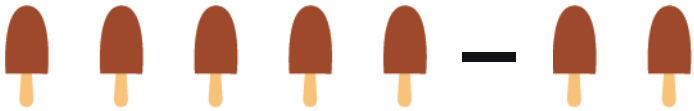

_ _ =

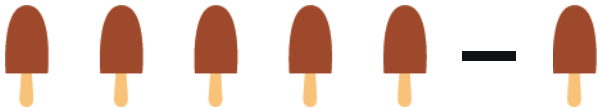

_ _ =

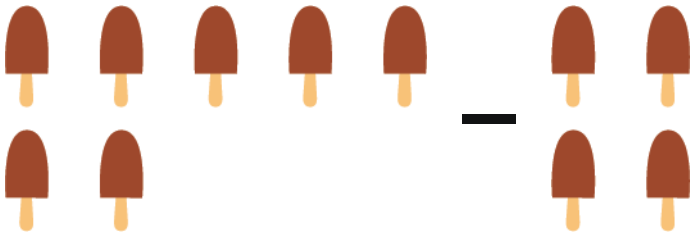

_ _ =

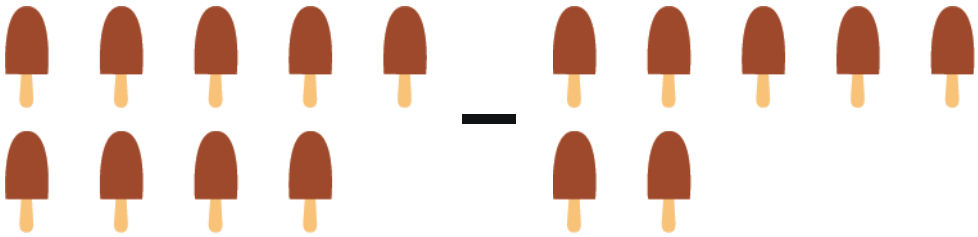

_ _ =

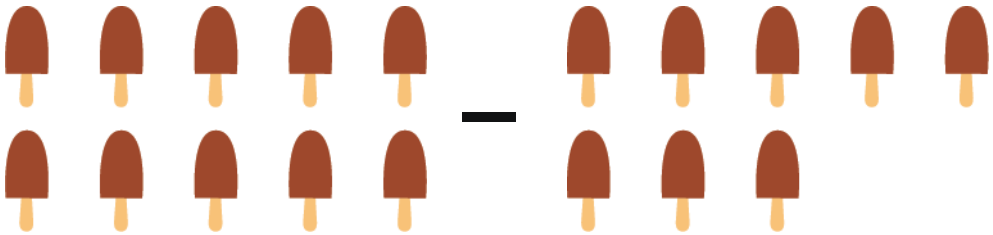

_ _ =

© www.k5learning.com

Subtract ice cream

Answers:

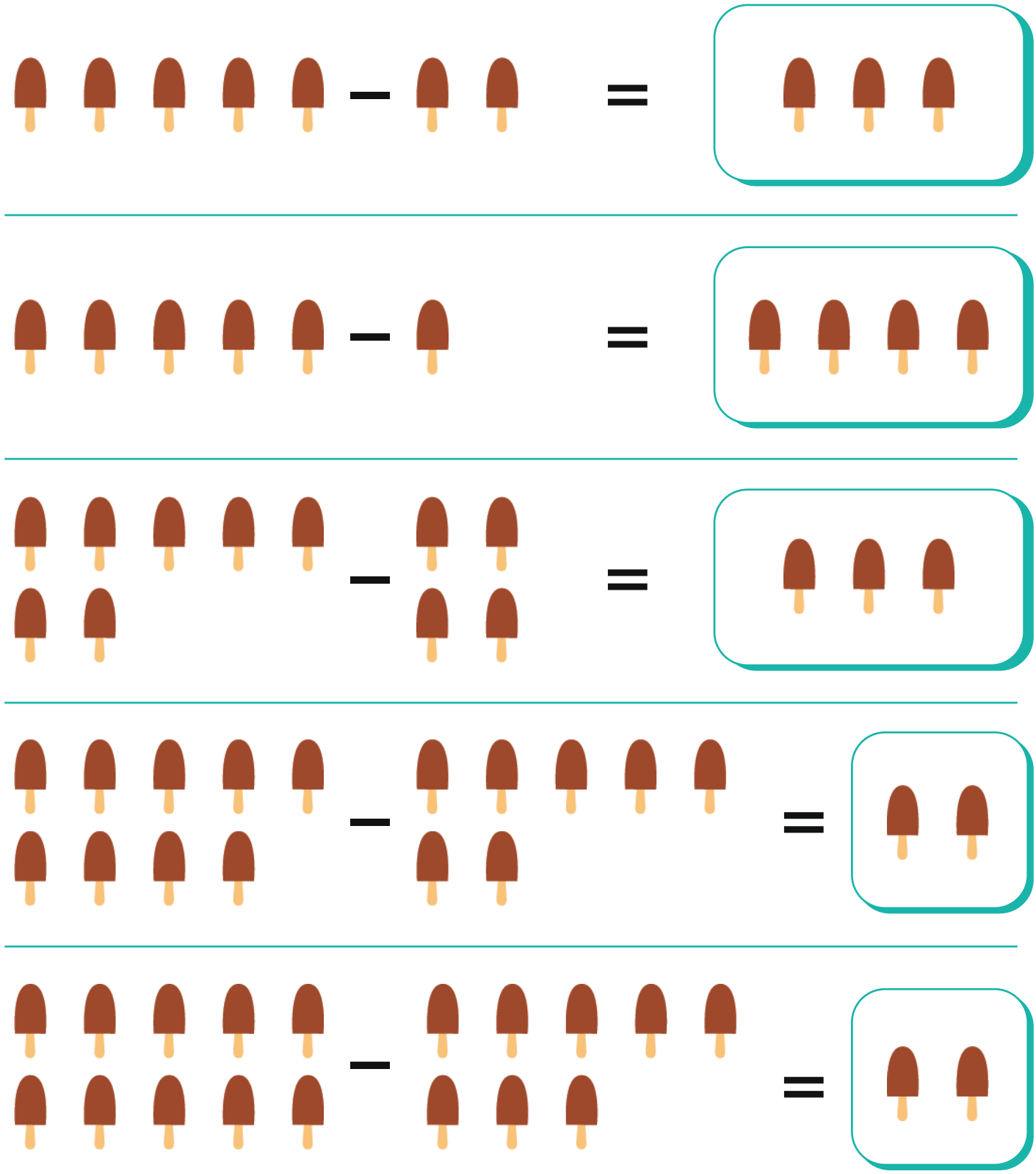

© www.k5learning.com