Counting pennies and nickels

Kindergarten Money Worksheet

Count the coins and match their value to the amounts shown.

1. 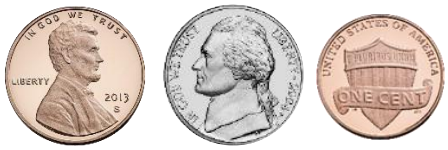
   - 9¢

2. 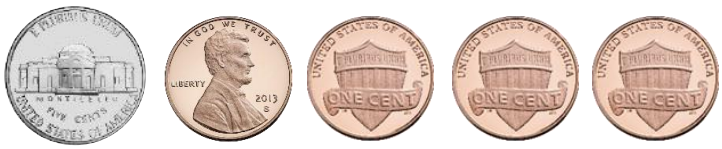
   - 12¢

3. 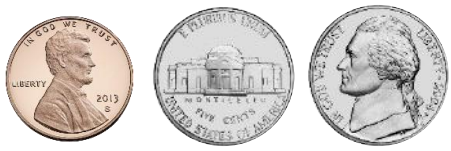
   - 7¢

4. 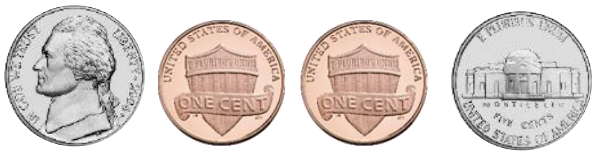
   - 17¢

5. 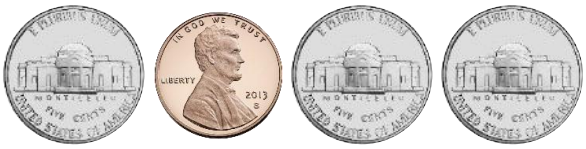
   - 11¢

6. 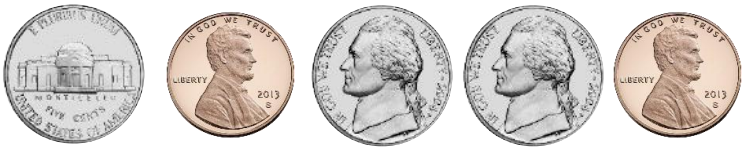
   - 16¢

© www.k5learning.com

Counting pennies and nickels

Kindergarten Money Worksheet

Answers:

1. 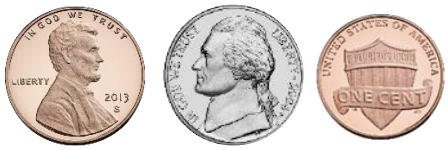

2. 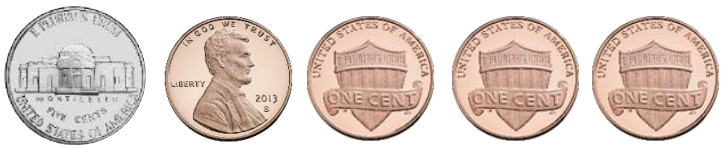

3. 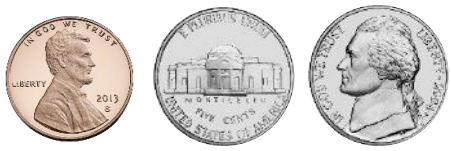

4. 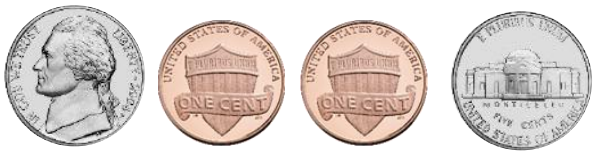

5. 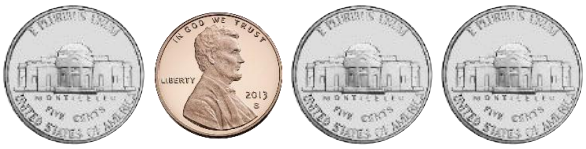

6. 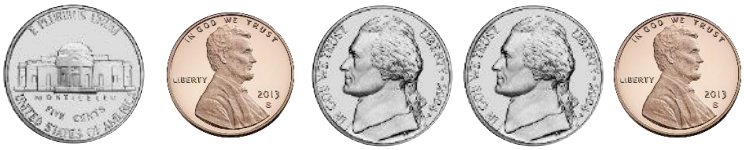

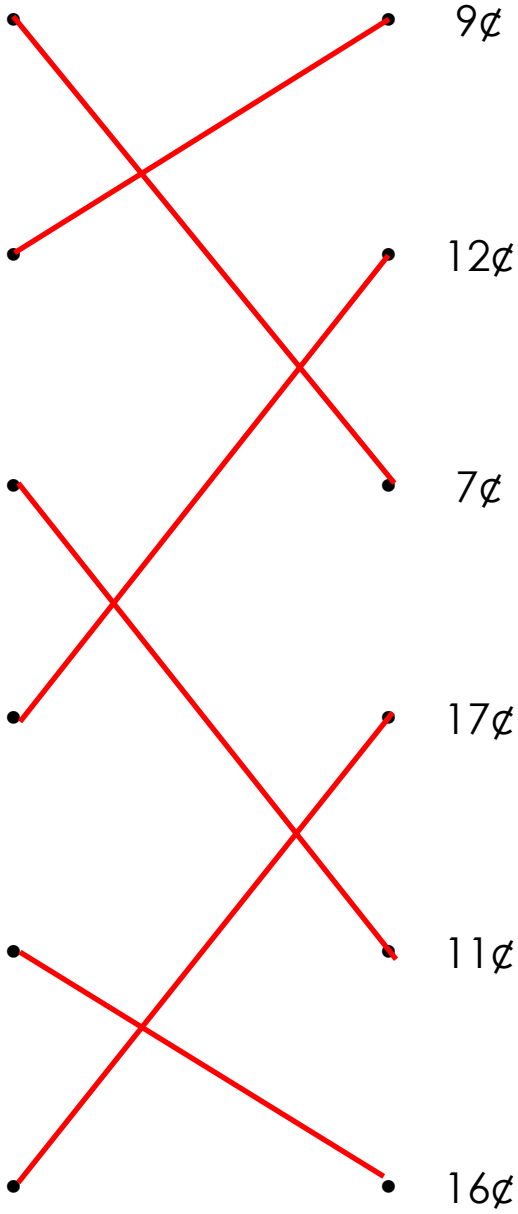

© www.k5learning.com