Christmas addition

Christmas Worksheet

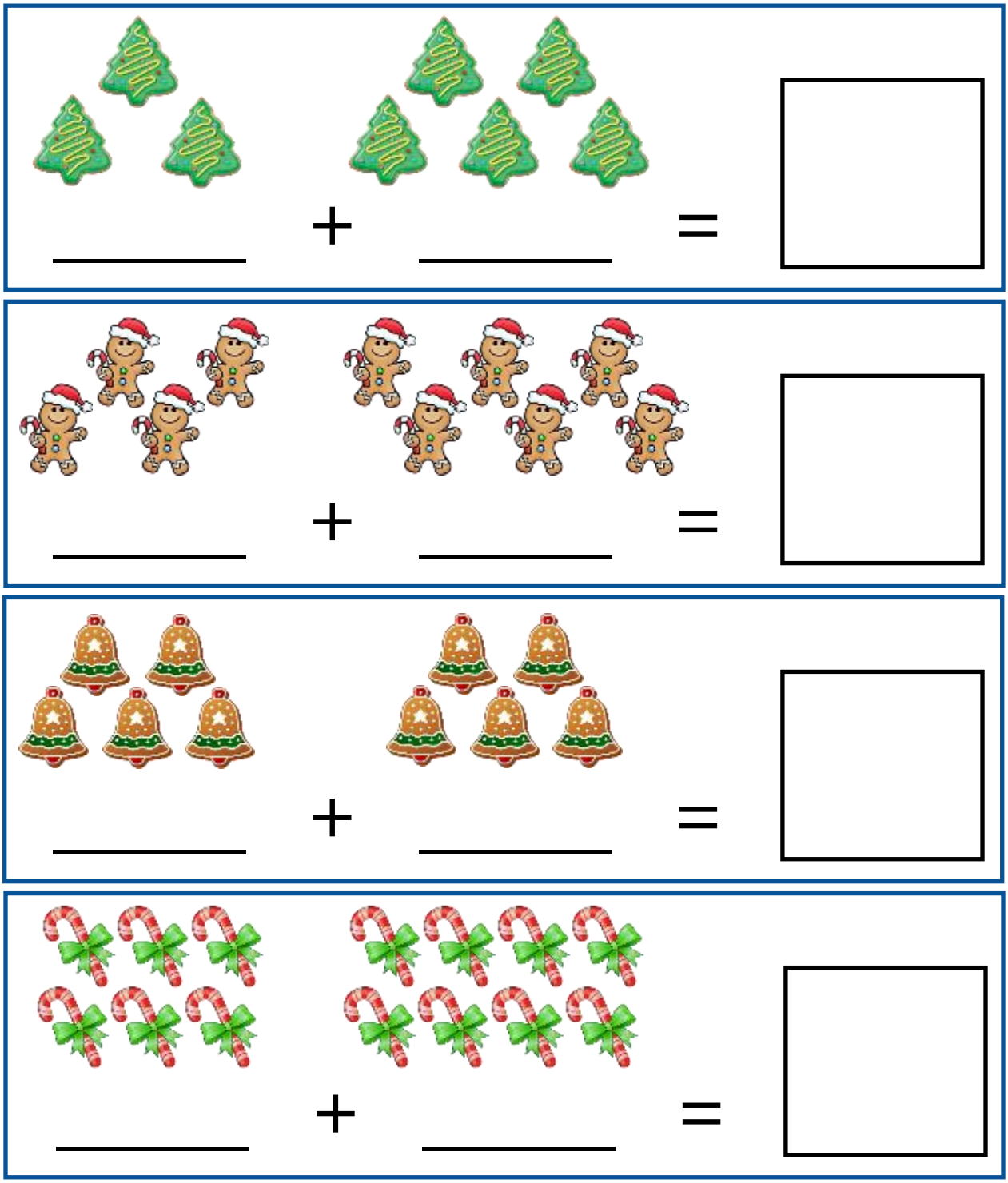

Count the objects and write the numbers.
Then solve the equations.

© www.k5learning.com

Christmas addition (Answers)

Christmas Worksheet

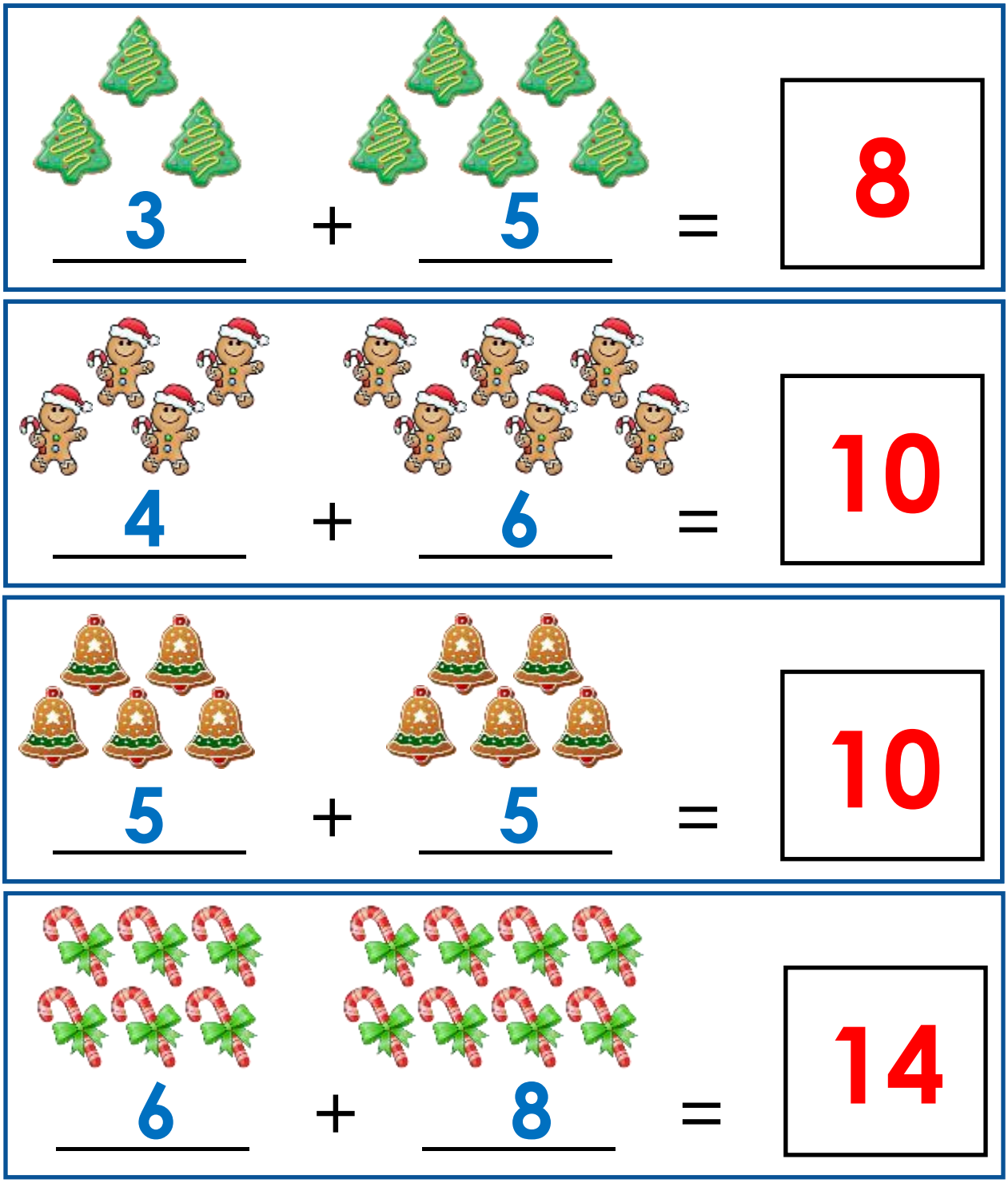

Count the objects and write the numbers.
Then solve the equations.

© www.k5learning.com