Adding & subtracting by counting 1s and 2s

Math Worksheet

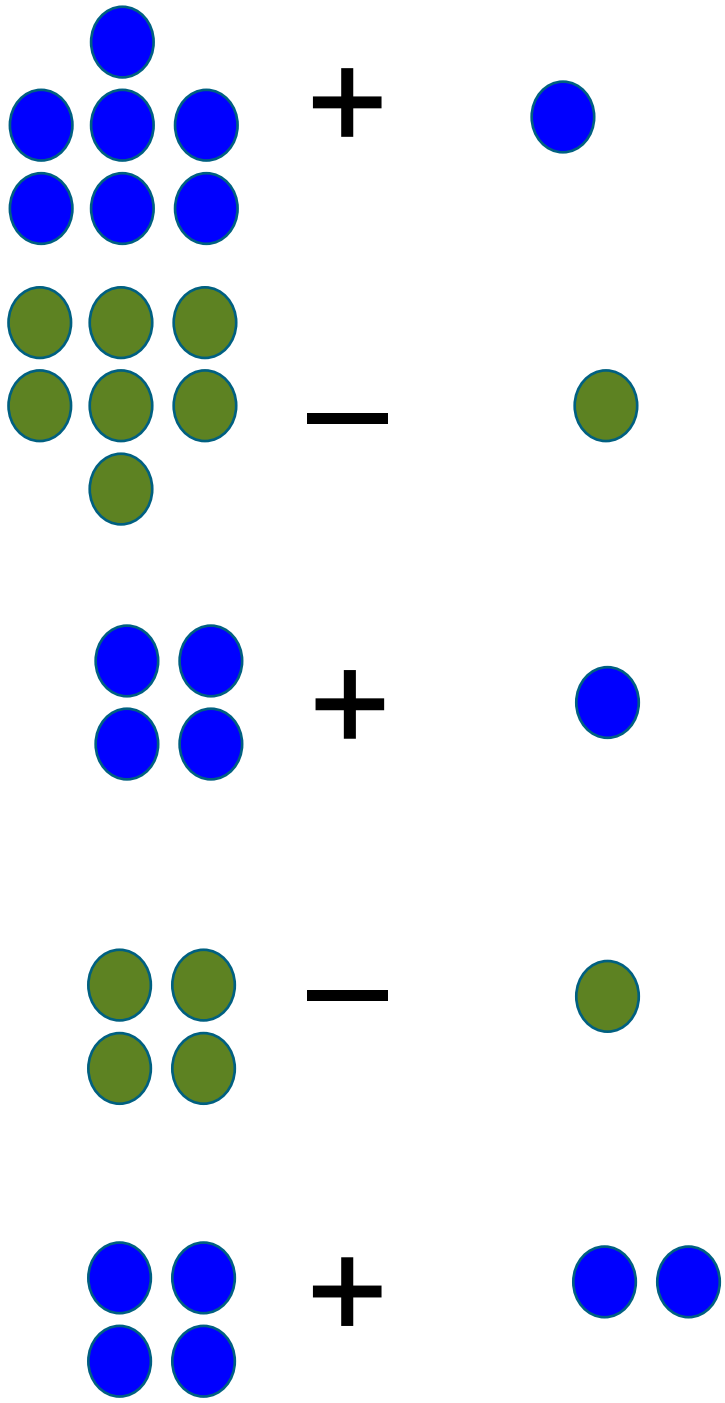

Count the circles. Write the numbers. Find the sum or difference.

___ + ___ = ___

___ − ___ = ___

___ + ___ = ___

___ − ___ = ___

___ + ___ = ___

Adding & subtracting by counting 1s and 2s

Math Worksheet

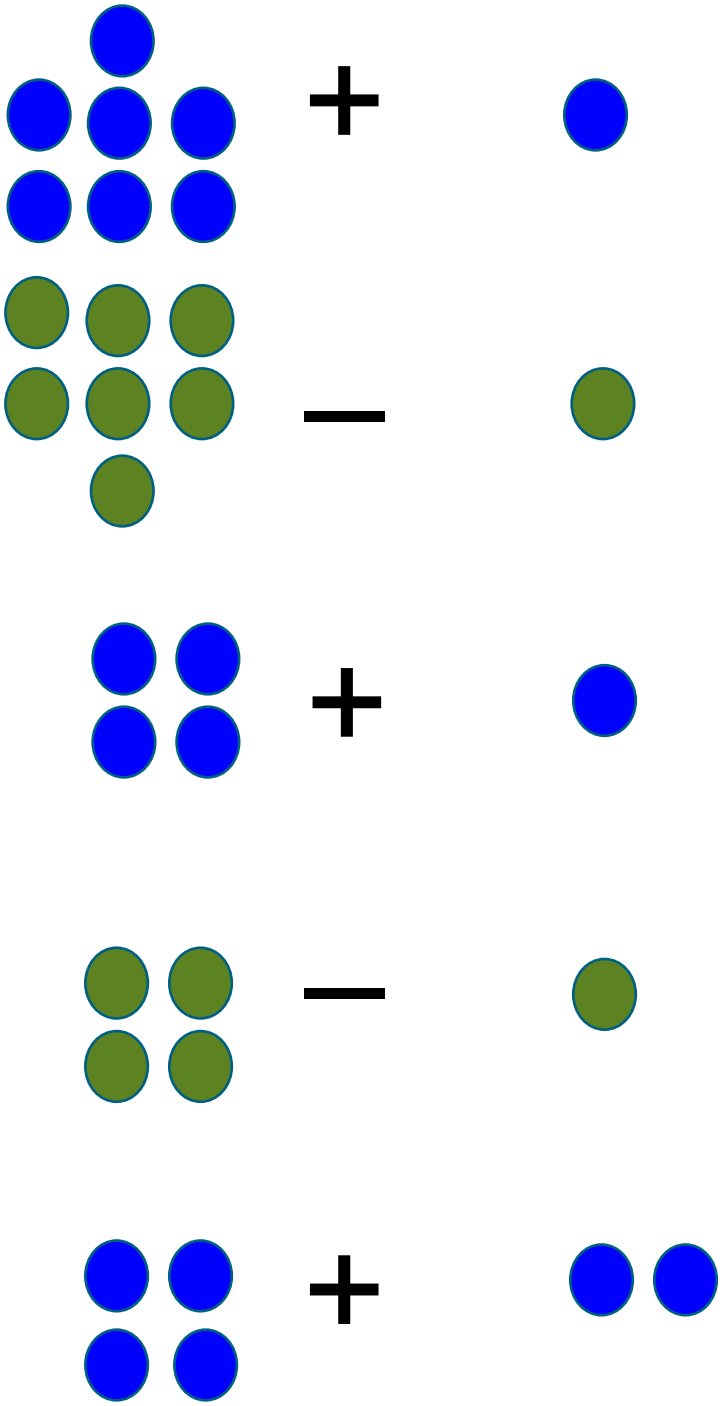

Count the circles. Write the numbers. Find the sum or difference.

7 + 1 = 8

7 - 1 = 6

4 + 1 = 5

4 - 1 = 3

4 + 2 = 6