Counting Coins Revision

Here are the four Australian coins with values less than one dollar:

50 cents	20 cents	10 cents	5 cents	100 cents = $1

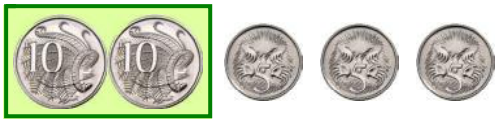

Count up →

20c 25c 30c 35c

Count two fives as a ten. →

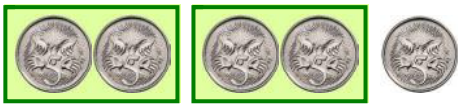

10c 20c 25c

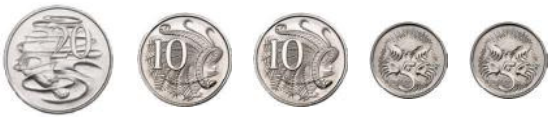

20c 30c 40c 45c 50c

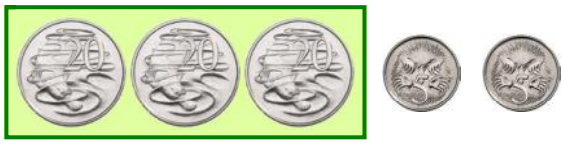

60c 65c 70c

1. How much money is there? Write the amount in cents.

a.

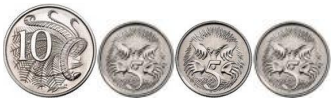

b.

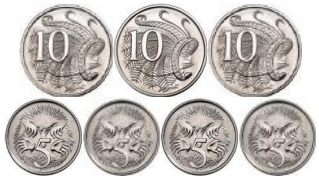

c.

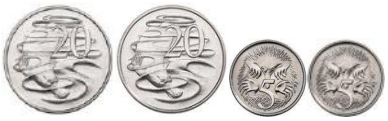

d.

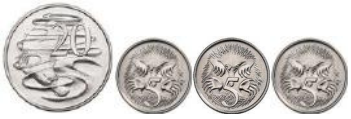

e.

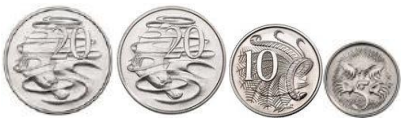

f.

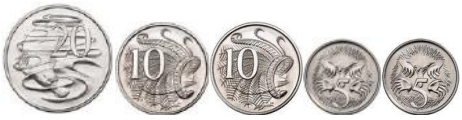

g.

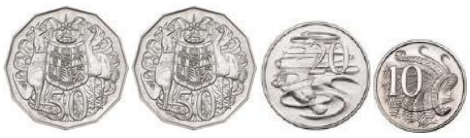

h.

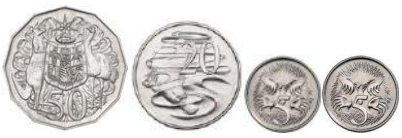

© Taina Maria Miller